NAME _____ DATE _____

ADDITION

Count, add and write the correct number.

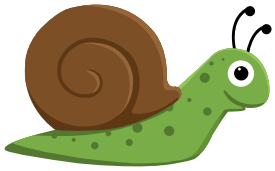

Add

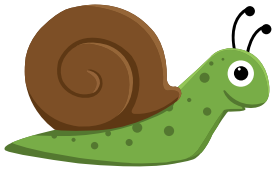

Give

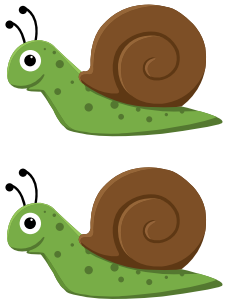

1 + 1 =

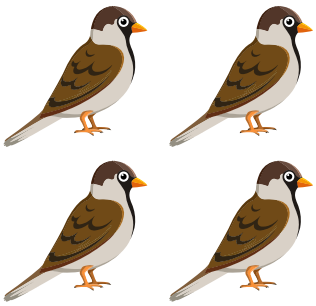

Add

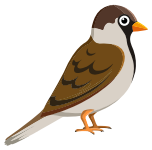

Give

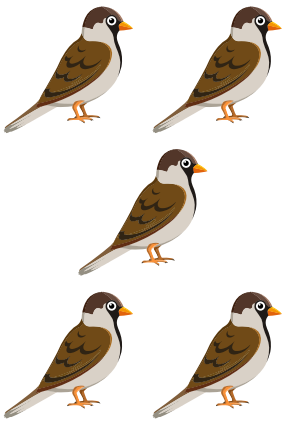

4 + 1 =

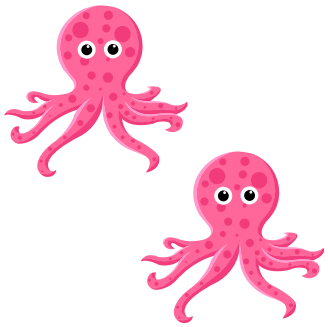

Add

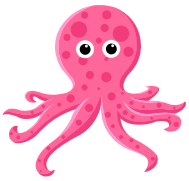

Give

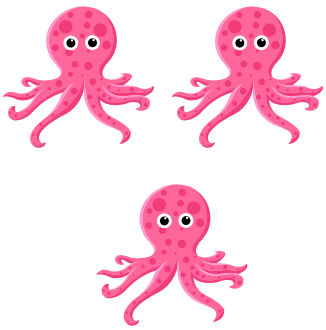

2 + 1 =

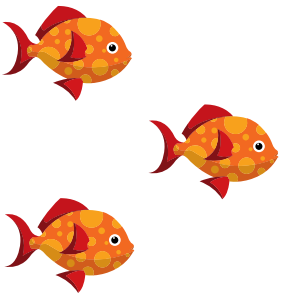

Add

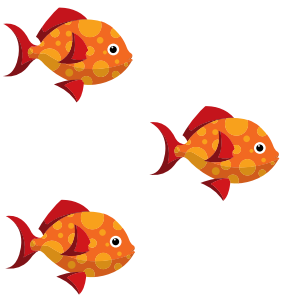

Give

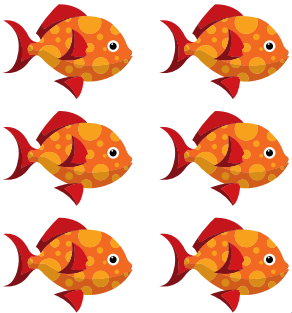

3 + 3 =

edubuzzkids.com © 2013. All Rights Reserved.