NAME _____ DATE _____

ADDITION

How many of each objects do you see? Add them up and write the correct number in the box.

Example:

4

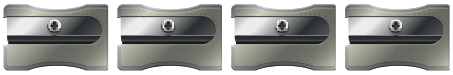

+ 3

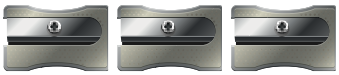

7 Sharpners

5

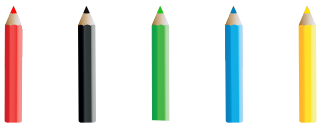

+ 5

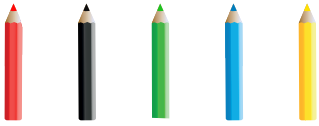

10 Color Pencils

5

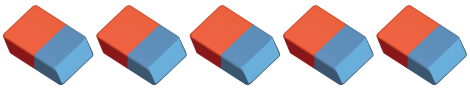

+ 4

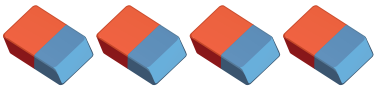

Erasers

6

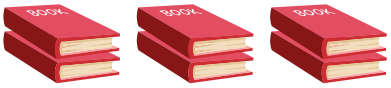

+ 2

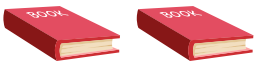

Books

4

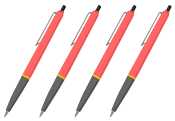

+ 2

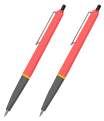

Pens

3

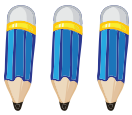

+ 1

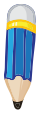

Pencils

edubuzzkids.com © 2013. All Rights Reserved.