NAME _____ DATE _____

ADDITION

How many of each objects do you see? Add them up and write the correct number in the box.

3

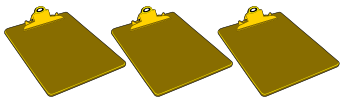

+ 1

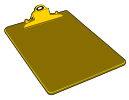

Pads

6

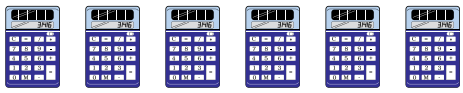

+ 3

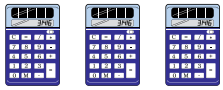

Calculators

6

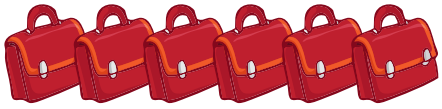

+ 4

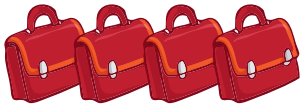

Bags

4

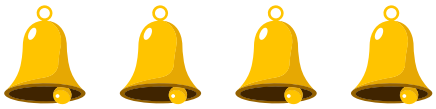

+ 1

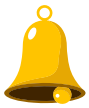

Bells

3

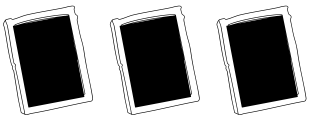

+ 3

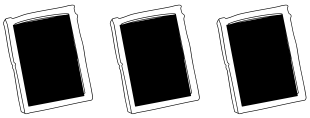

Slates

2

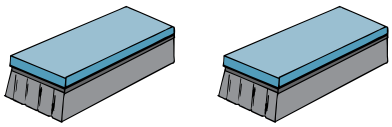

+ 1

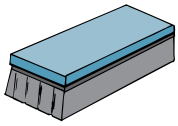

Dusters

edubuzzkids.com © 2013. All Rights Reserved.