NAME _____ DATE _____

COUNT HOW MANY

Circle the numeral showing the number of objects.

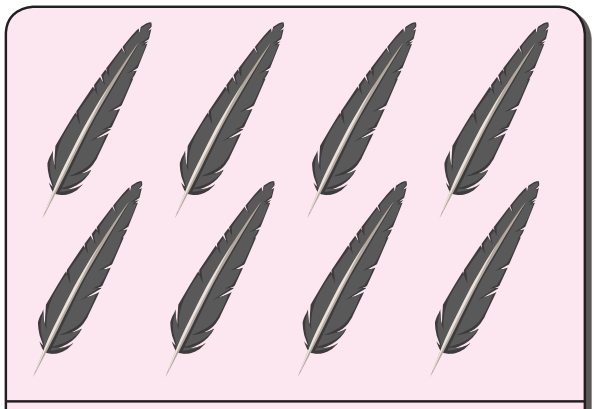

8 2 9

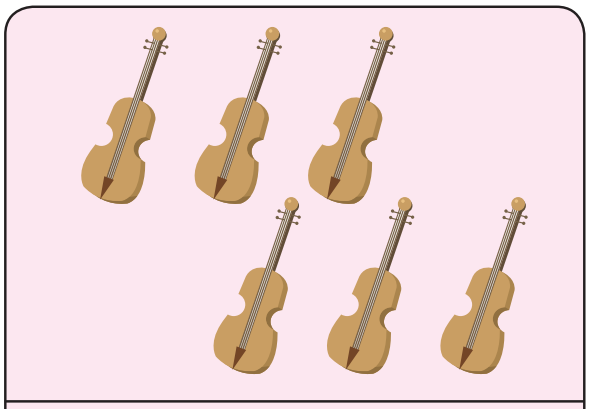

5 6 3

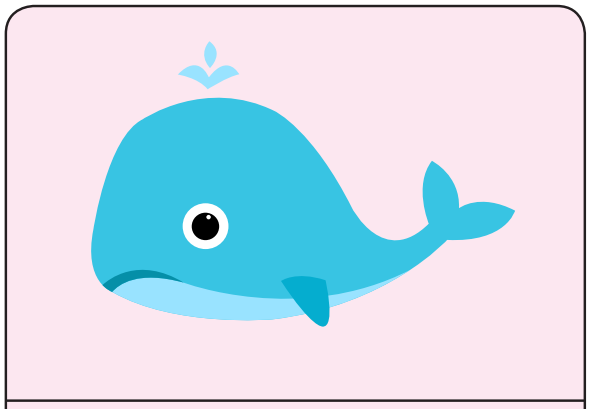

1 7 4

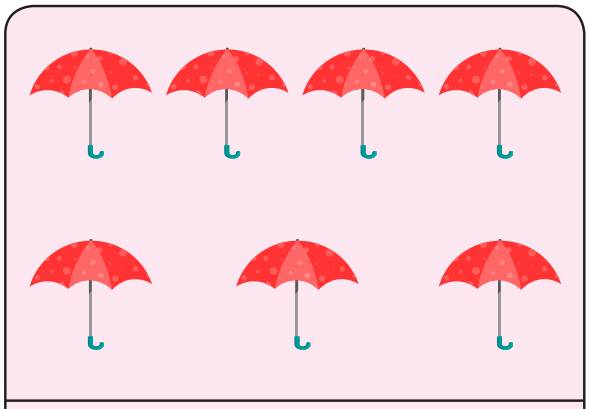

2 1 7

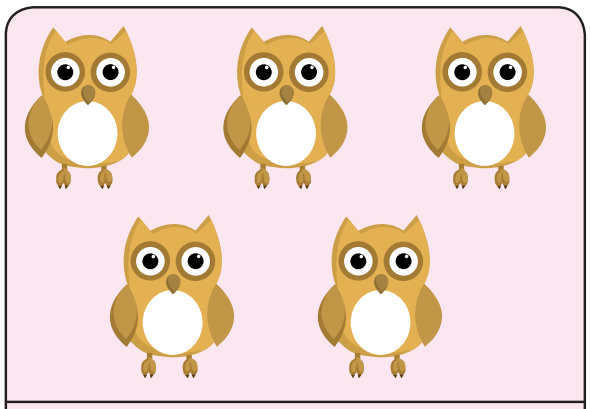

5 9 6

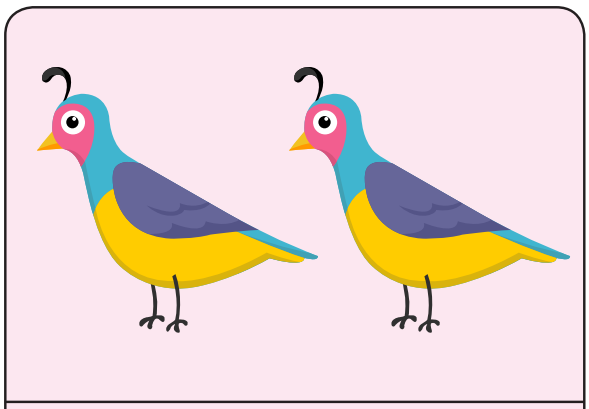

4 8 2

edubuzzkids.com © 2013. All Rights Reserved.