NAME _____ DATE _____

COMPARING

Write the number of items in each set. Then circle the set that is greater in number. Write a statement to compare the two sets.

1)

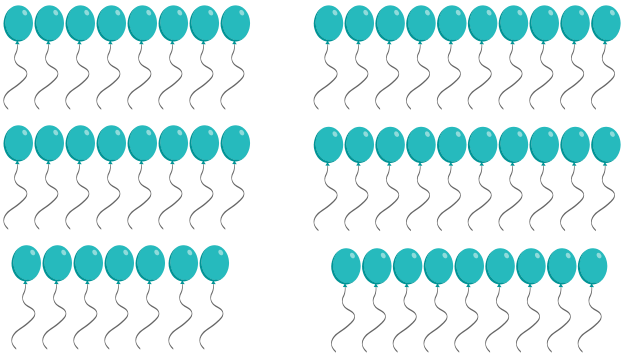

___ ___

____ is greater than ____

2)

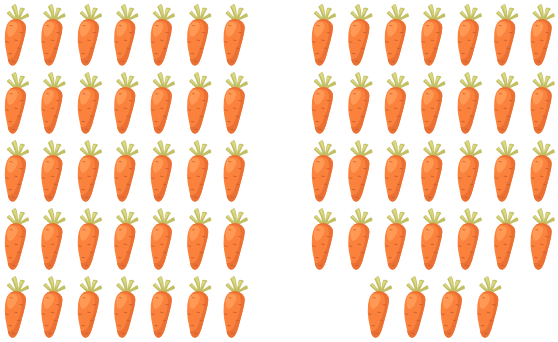

___ ___

____ is greater than ____

3)

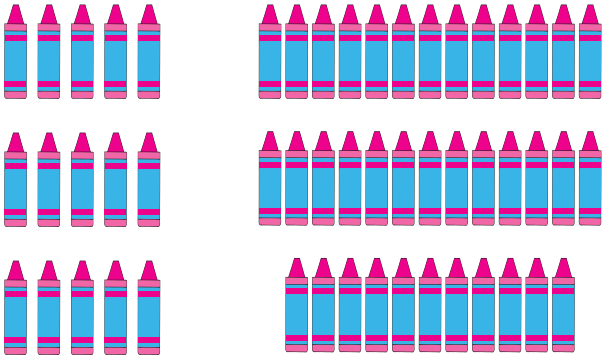

___ ___

____ is greater than ____

4)

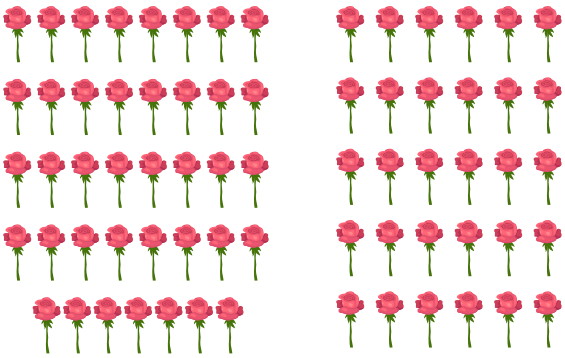

___ ___

____ is greater than ____

5)

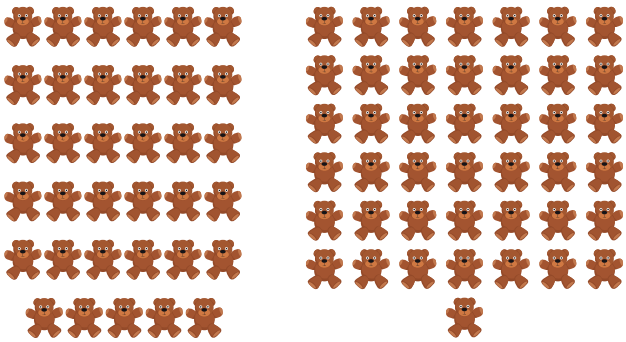

___ ___

____ is greater than ____

6)

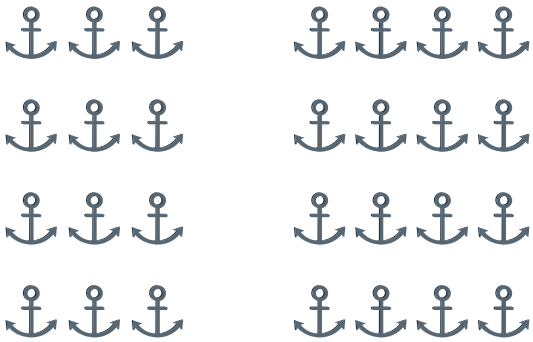

___ ___

____ is greater than ____

edubuzzkids.com © 2013. All Rights Reserved.