NAME _____ DATE _____

# FRACTIONS

**Halves, thirds and fourths.**

1.

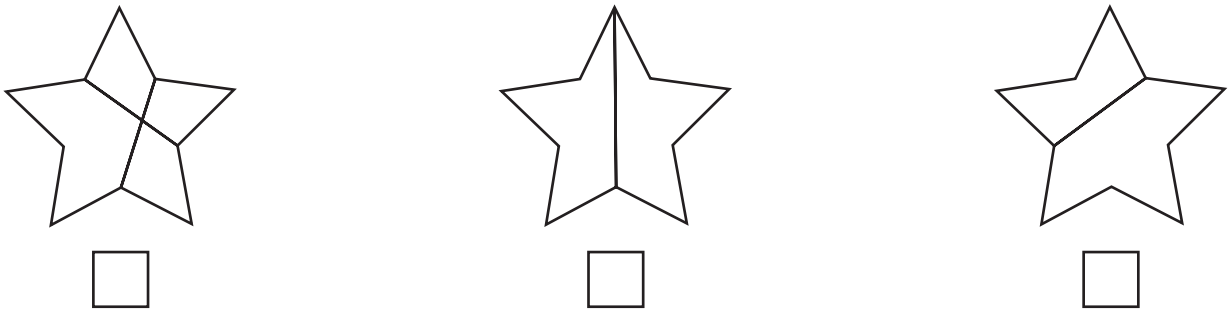

Which figure show a half of?

2.

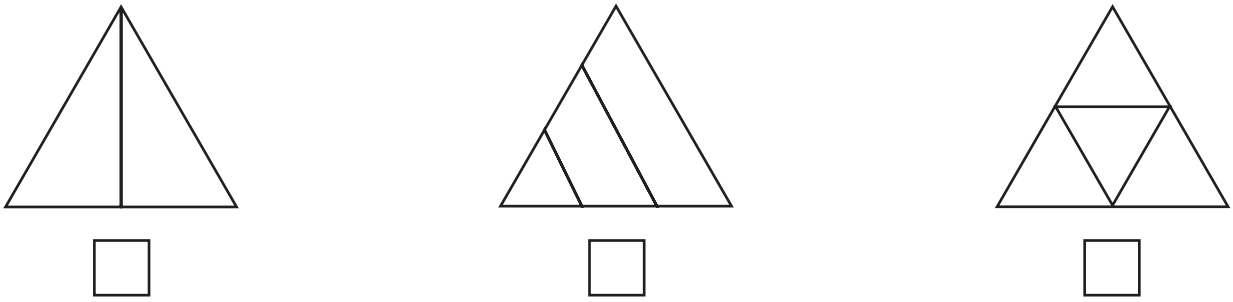

Which figure show a fourth of?

3.

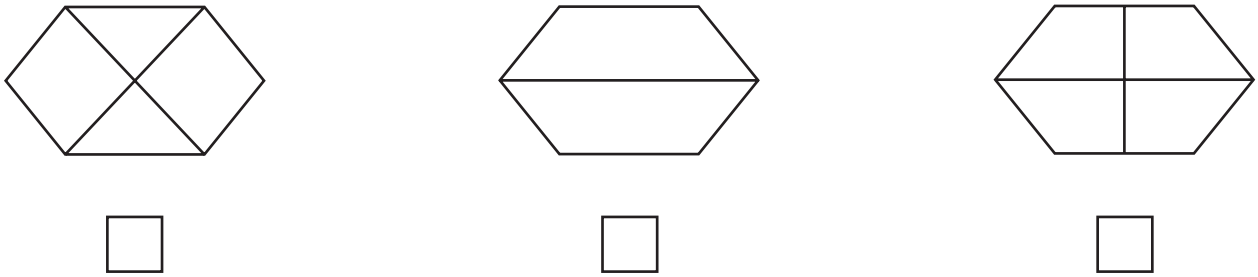

Which figure show a fourth of?

4.

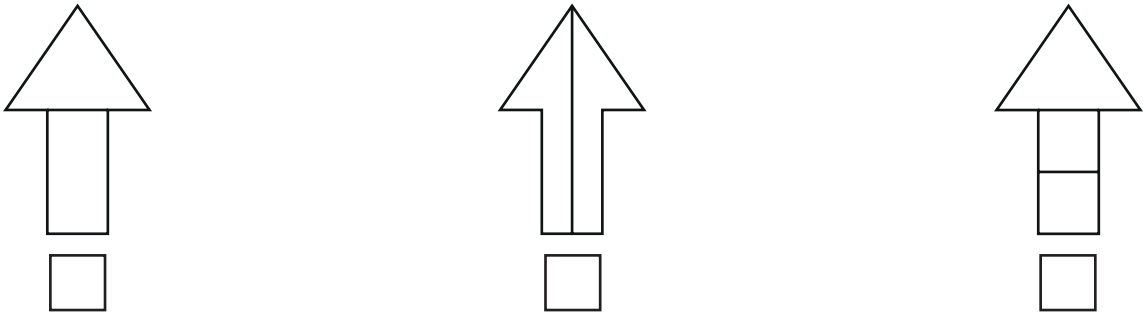

Which figure show a half of?

edubuzzkids.com © 2013. All Rights Reserved.