NAME _____ DATE _____

SYMMETRY

Divide the shapes into two equal parts

1.

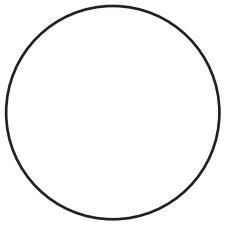

Draw a line to make this circle into 2 equal parts.

2.

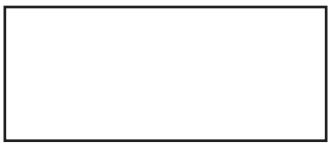

Draw a line to make this rectangle into 2 equal parts.

3.

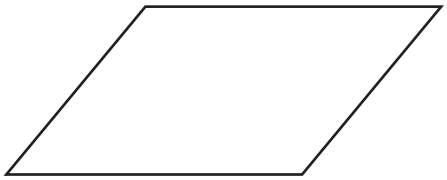

Draw a line to make this parallelogram into 2 equal parts.

4.

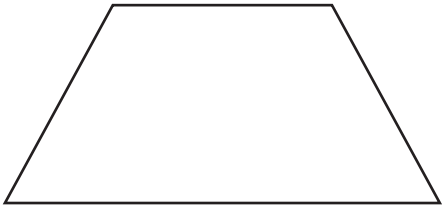

Draw a line to make this trapezoid into 2 equal parts.

edubuzzkids.com © 2013. All Rights Reserved.