NAME _____ DATE _____

EQUIVALENT COINS

Check the set that shows the correct amount. Fill in the place value chart to match.

1)

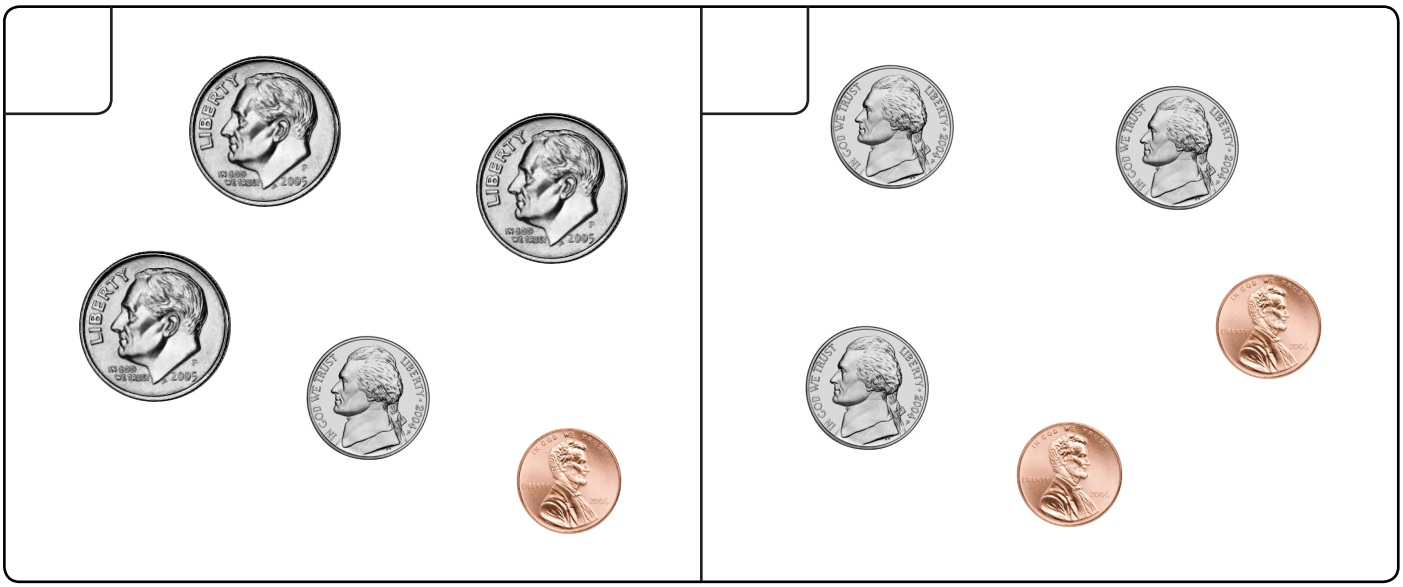

36 cents.

Tens	Ones

2)

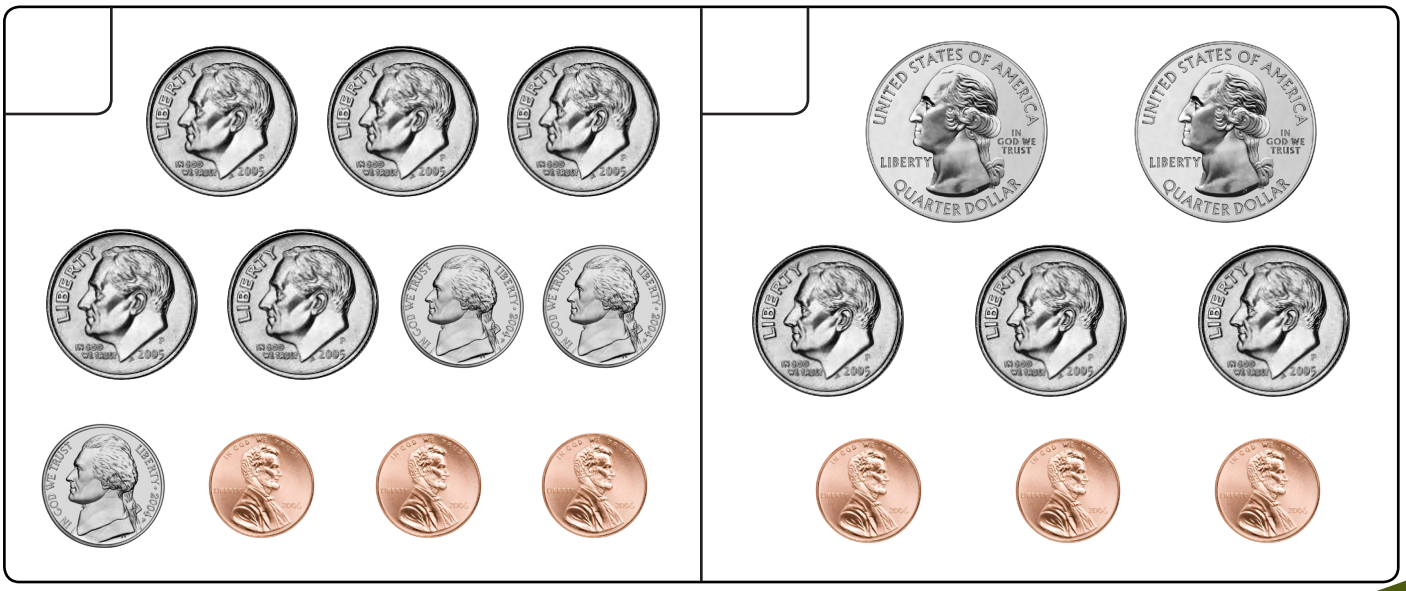

83 cents.

Tens	Ones

edubuzzkids.com © 2013. All Rights Reserved.