NAME _____ DATE _____

WAYS TO MAKE 9!

Use the picture to help you write all of the different ways to make 9.

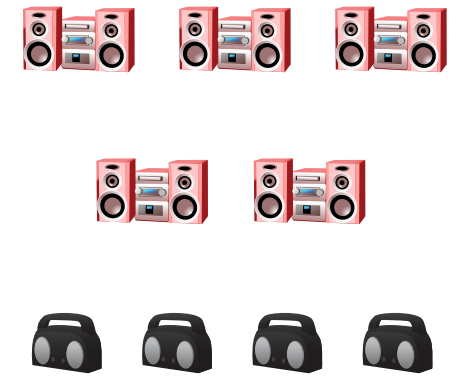

☐ + 4

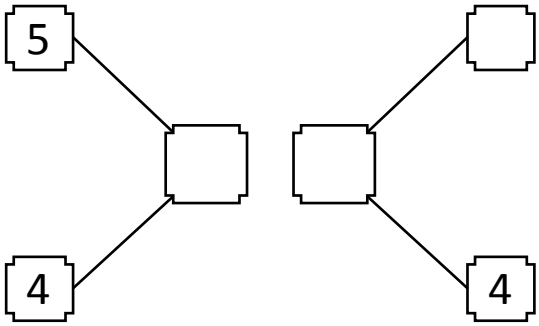

4 + ☐

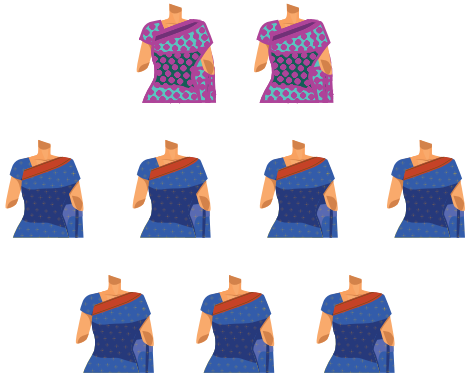

☐ + 7

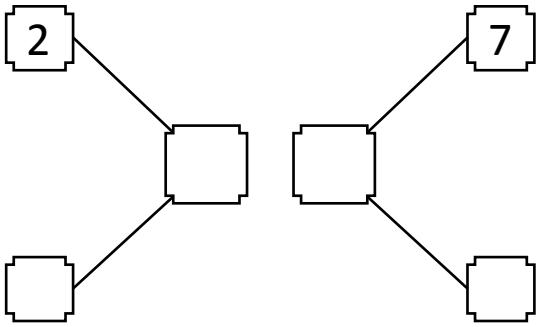

7 + ☐

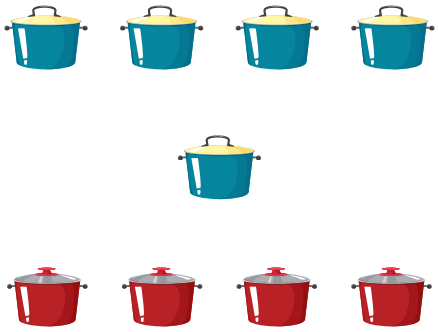

5 + ☐

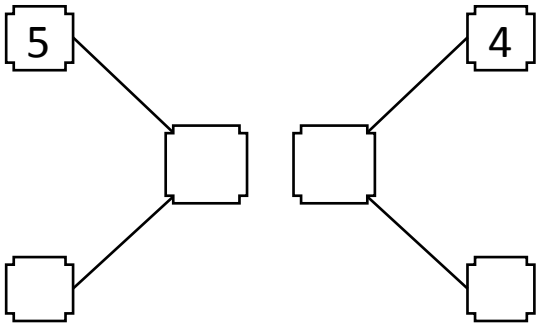

4 + ☐

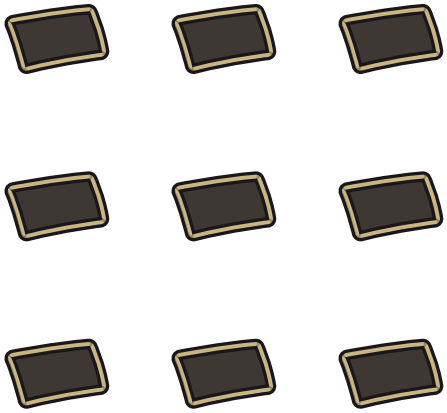

☐ + ☐

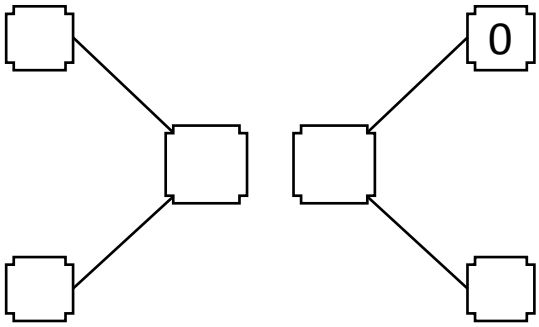

☐ + 0

edubuzzkids.com © 2013. All Rights Reserved.