NAME _____ DATE _____

WAYS TO MAKE 6!

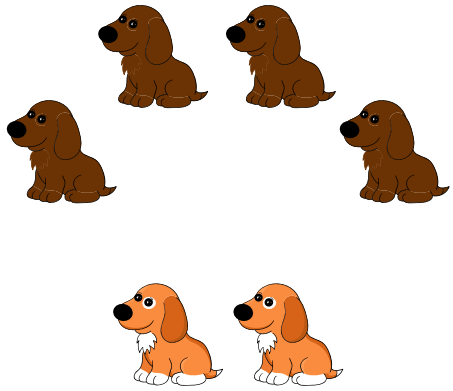

Use the picture to help you write all of the different ways to make 6.

4 + 2

2 + 4

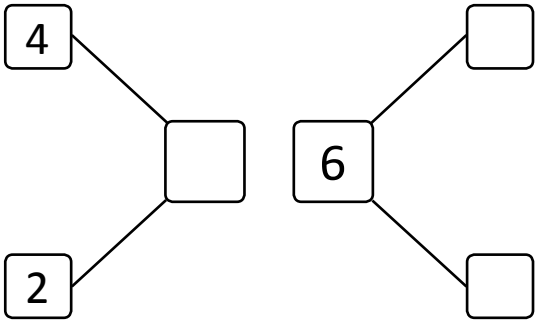

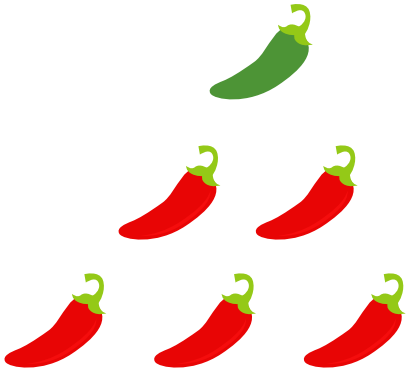

1 + 5

5 + 1

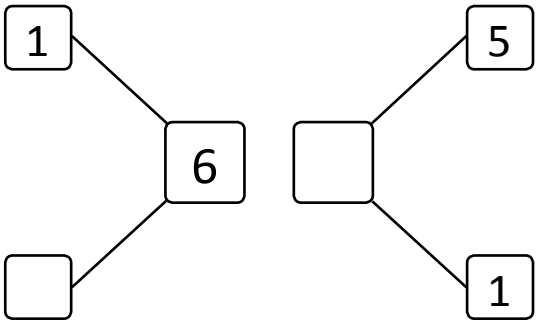

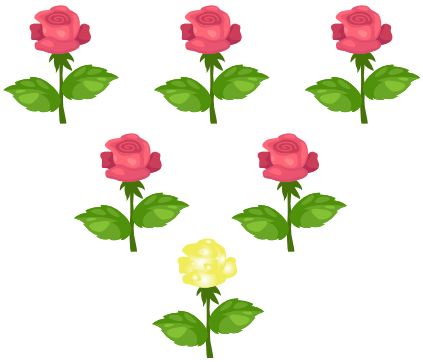

5 + ☐

1 + ☐

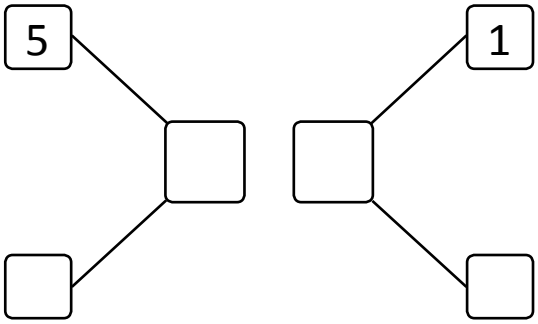

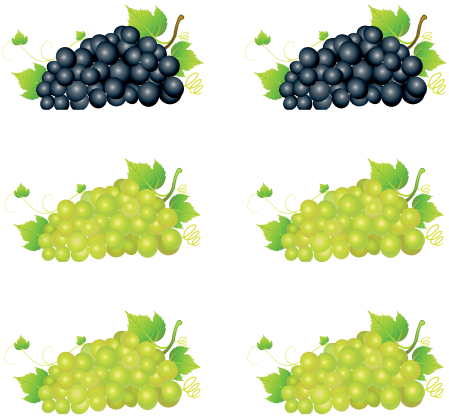

☐ + 4

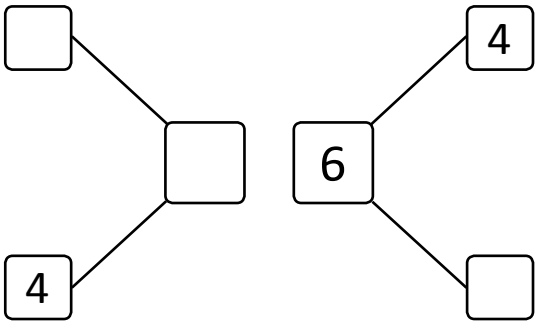

4 + ☐

edubuzzkids.com © 2013. All Rights Reserved.