NAME _____ DATE _____

WAYS TO MAKE 7!

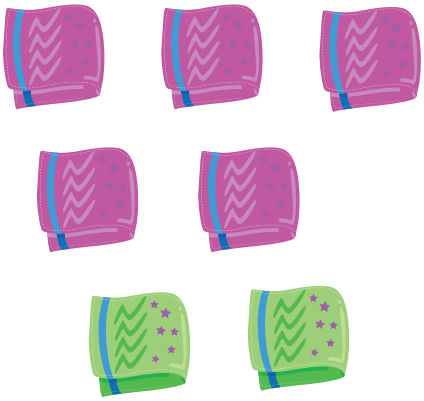

Use the picture to help you write all of the different ways to make 7.

☐ + ☐

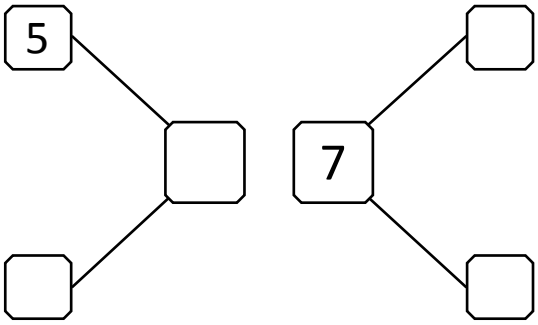

2 + ☐

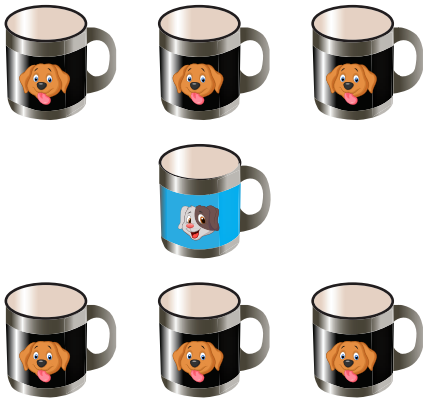

☐ + 1

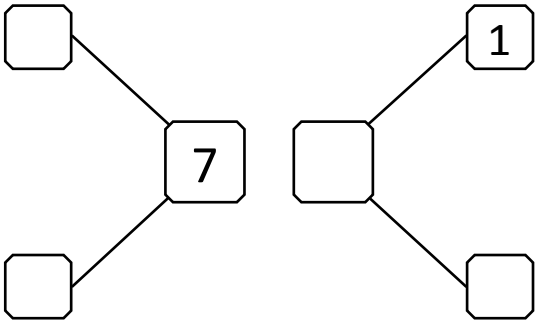

1 + ☐

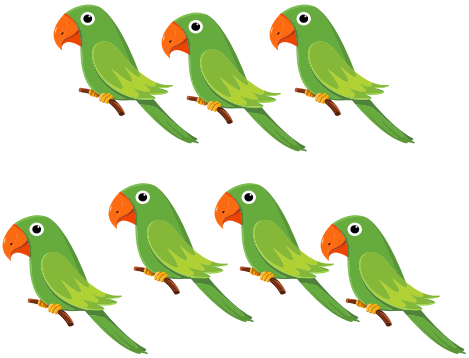

0 + ☐

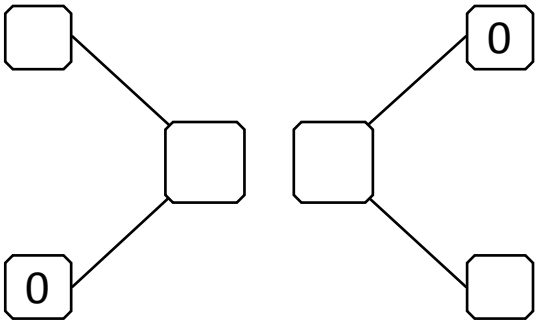

7 + ☐

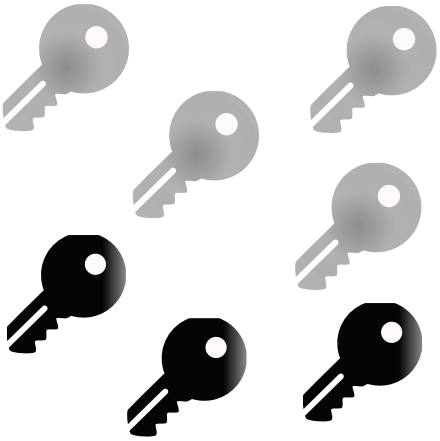

☐ + 3

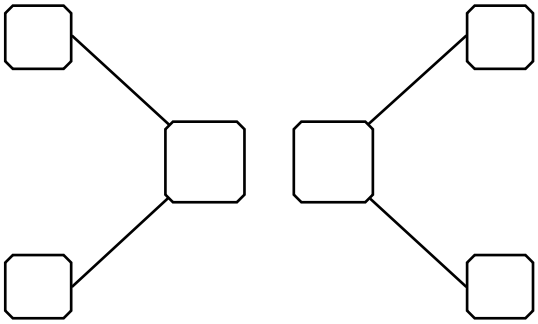

☐ + 4

edubuzzkids.com © 2013. All Rights Reserved.