NAME _____ DATE _____

NUMBER BOND

Use the picture to write the number sentences and the number bond.

1)

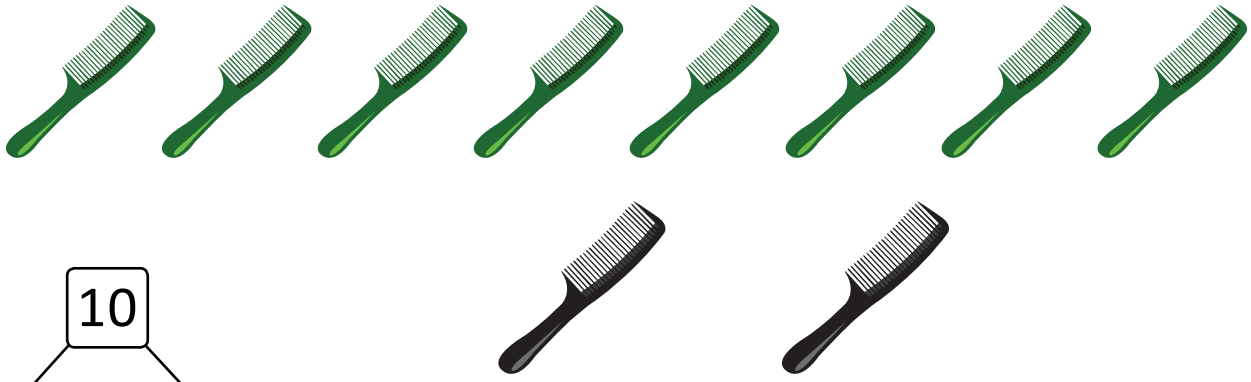

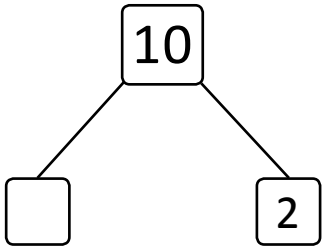

___ green combs + ___ black combs = ____ combs.

2)

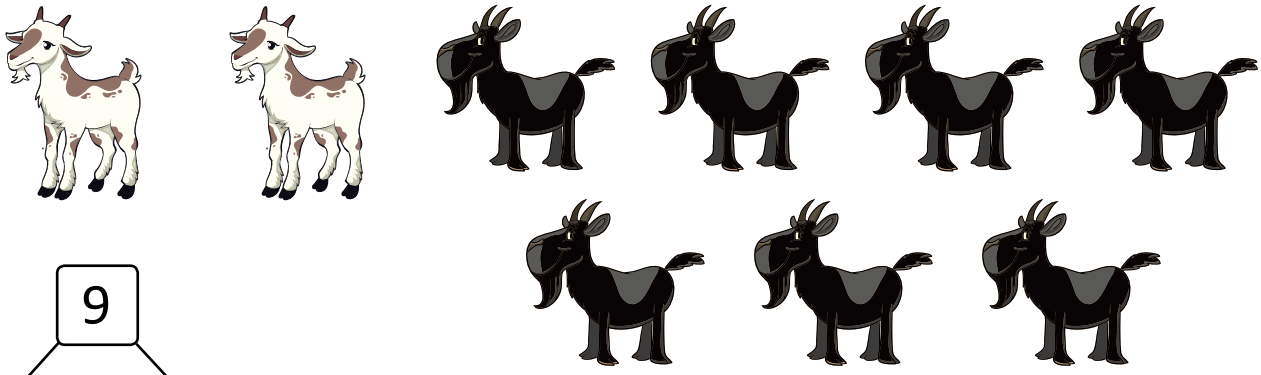

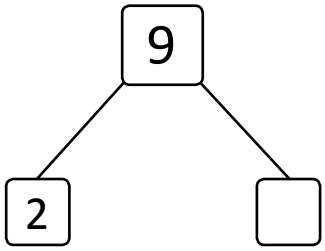

___ white goats + ___ black goats = ___ goats.

3)

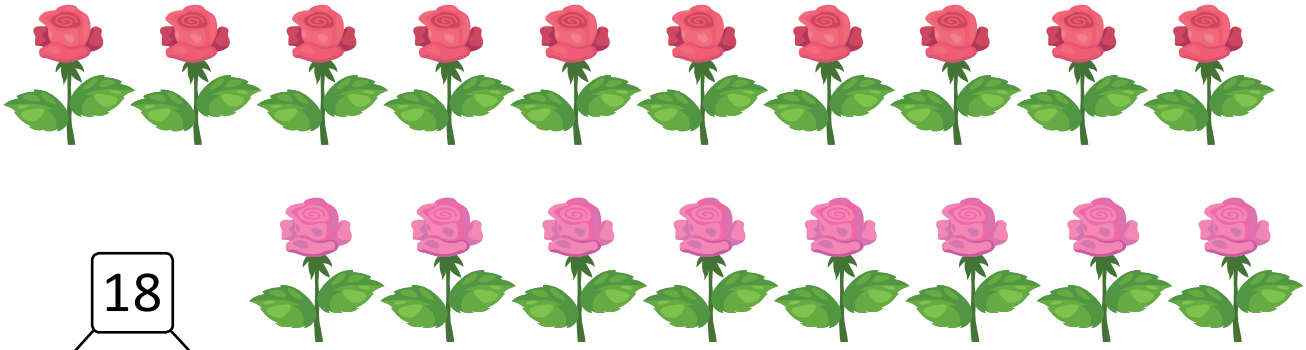

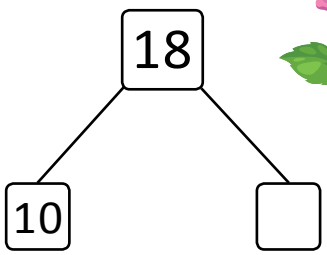

____ red roses + ___ pink roses = ____ flowers.

edubuzzkids.com © 2013. All Rights Reserved.