NAME _____ DATE _____

COUNTING TENS AND ONES

Circle ten. How many tens and ones?

1.

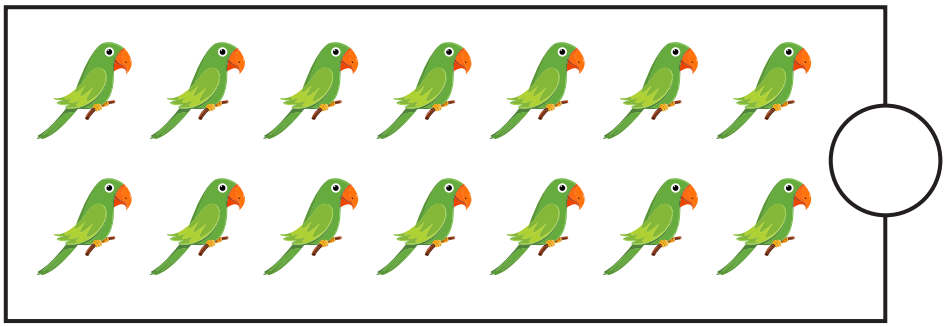

is the same as

___ ten and ___ ones.

2.

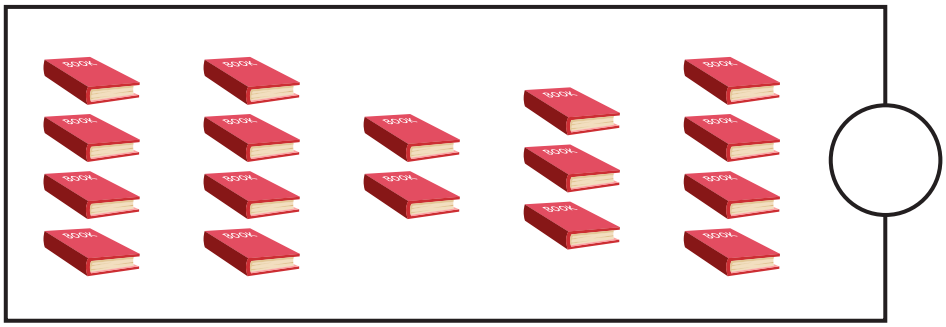

is the same as

___ ten and ___ ones.

3.

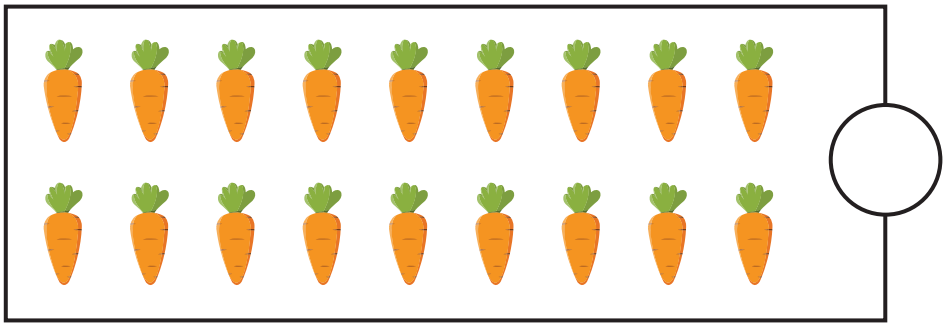

is the same as

___ ten and ___ ones.

4.

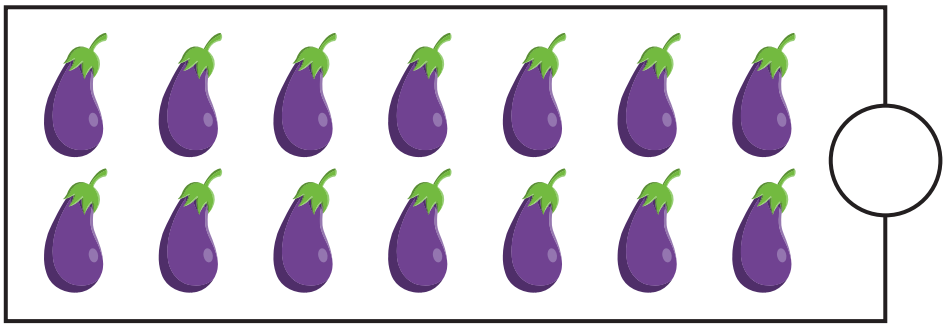

is the same as

___ ten and ___ ones.

edubuzzkids.com © 2013. All Rights Reserved.