NAME _____ DATE _____

COUNTING OBJECTS (BY TENS AND ONES)

Count the number of objects in each group and then fill in the number bond and place value chart. Complete the number sentences by adding the tens and ones.

1)

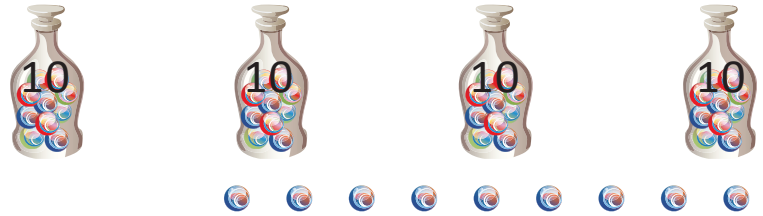

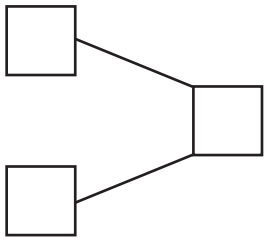

4 x 10 = 40

9 x 1 = 9

____ + ____ = ____

____ tens + ____ ones = ____.

2)

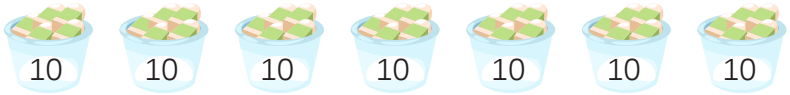

7 x 10 = 70

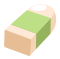

1 x 1 = 1

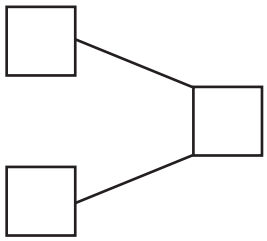

____ + ____ = ____

____ tens + ____ one = ____.

3)

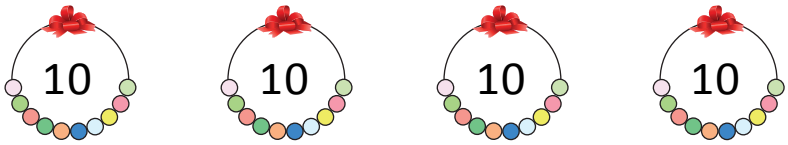

4 x 10 = 40

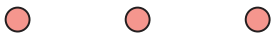

3 x 1 = 3

Tens	Ones

____ + ____ = ____

____ tens + ____ ones = ____.

4)

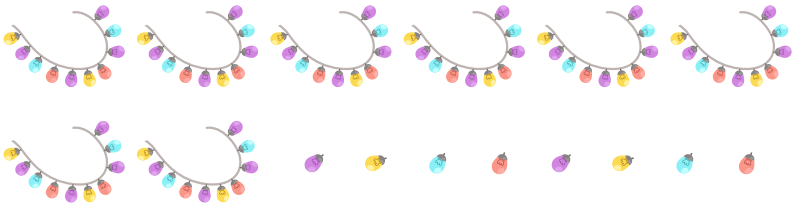

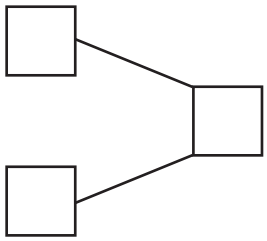

8 x 10 = 80

8 x 1 = 8

____ + ____ = ____

____ tens + ____ ones = ____.

edubuzzkids.com © 2013. All Rights Reserved.