NAME _____ DATE _____

COUNTING

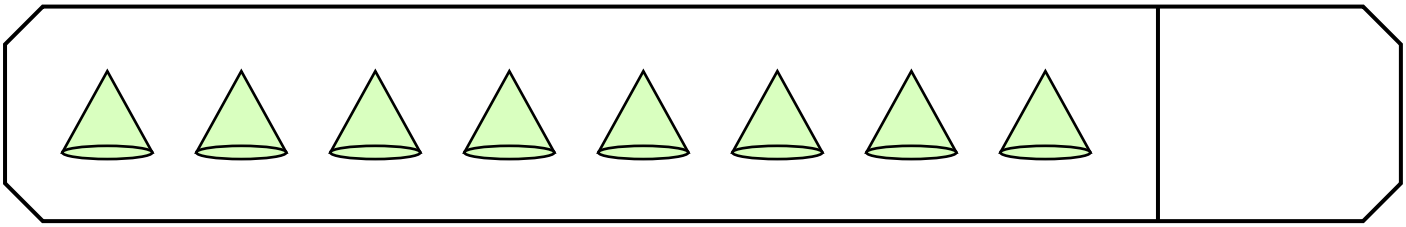

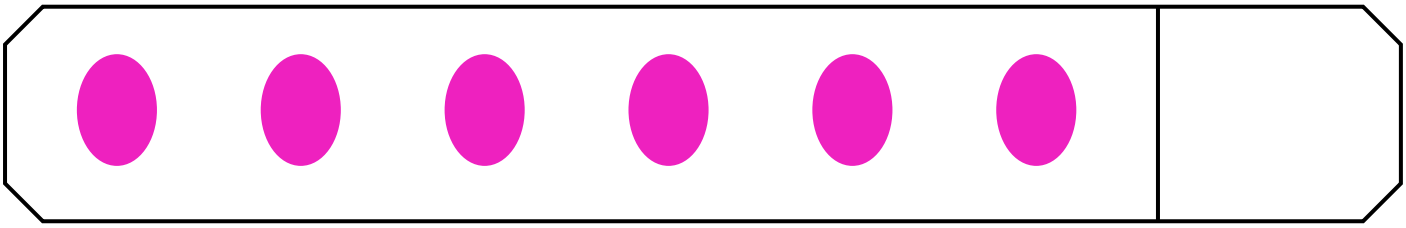

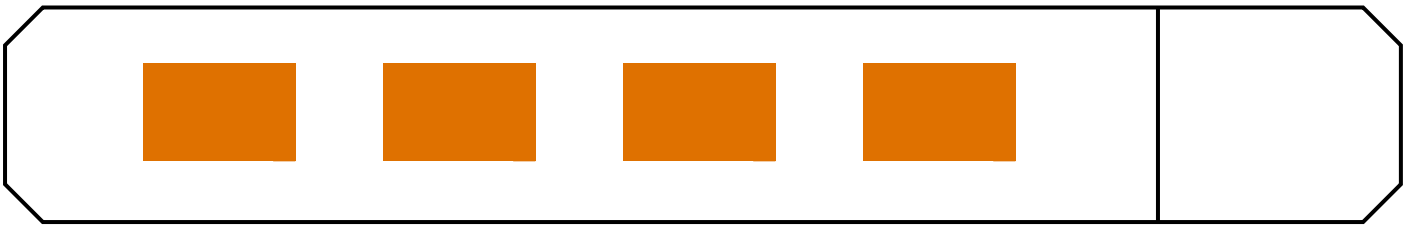

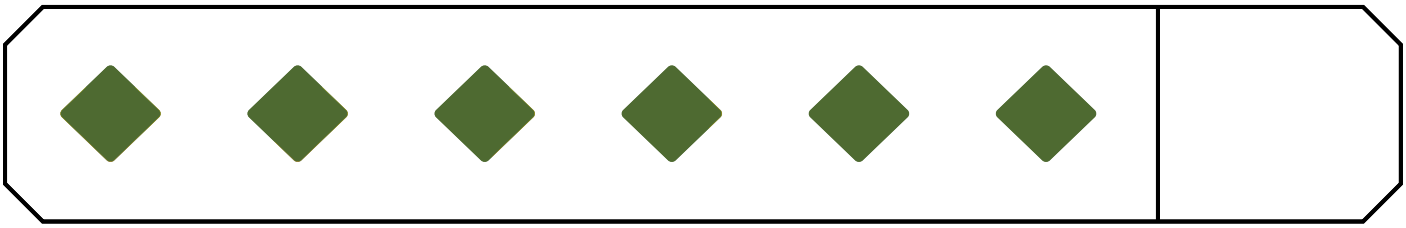

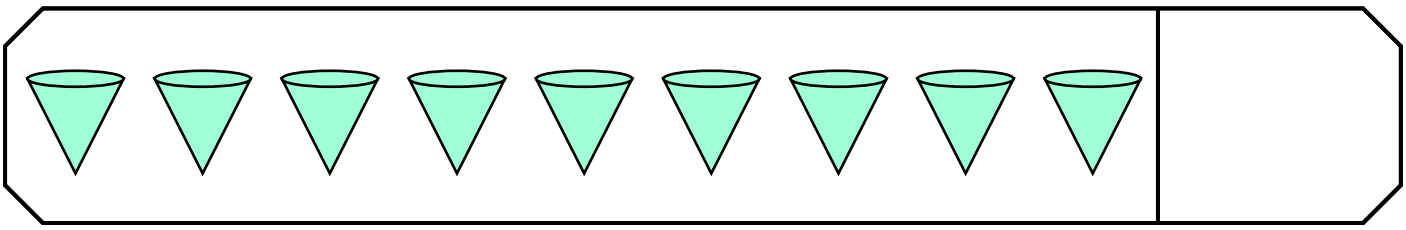

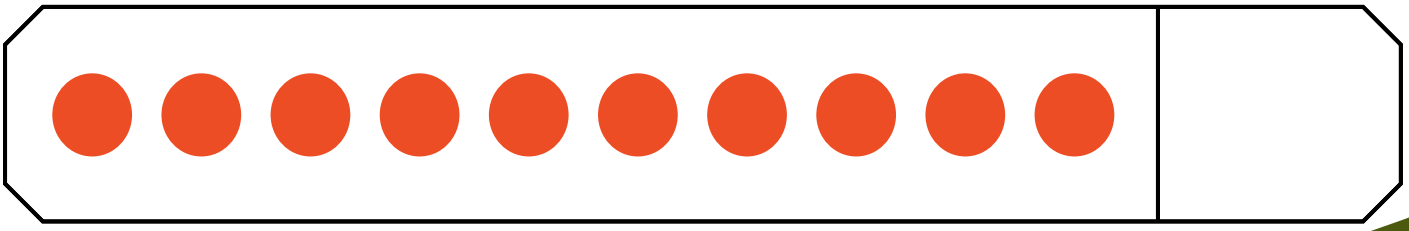

Observe some questions that the group of objects 5 circled that makes counting the total number of objects easier and write the correct figure in the given box.

edubuzzkids.com © 2013. All Rights Reserved.