NAME _____ DATE _____

WAYS TO MAKE 6

Use the picture to help you write all of the different ways to make 6 using subtraction.

Example:

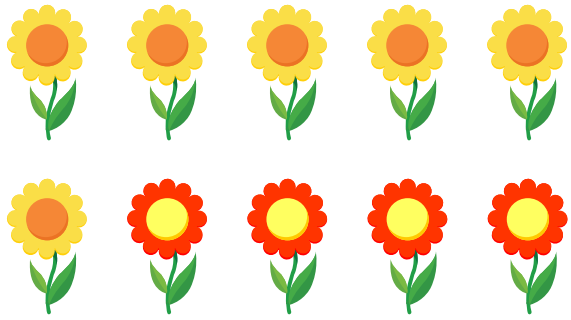

10 – 4

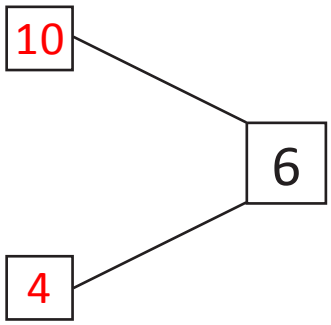

1)

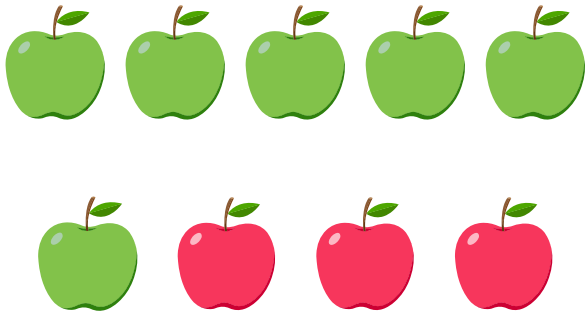

9 – ☐

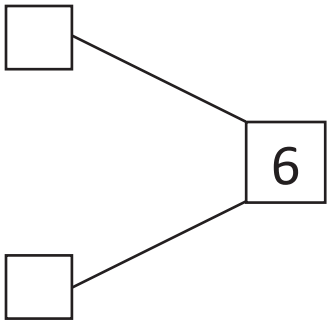

2)

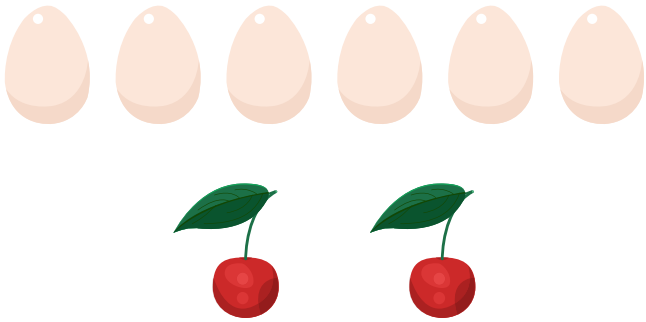

8 – ☐

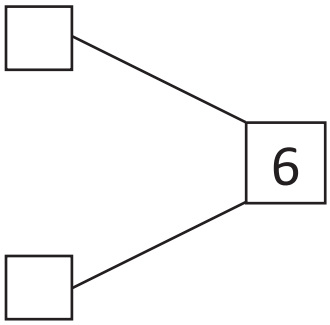

3)

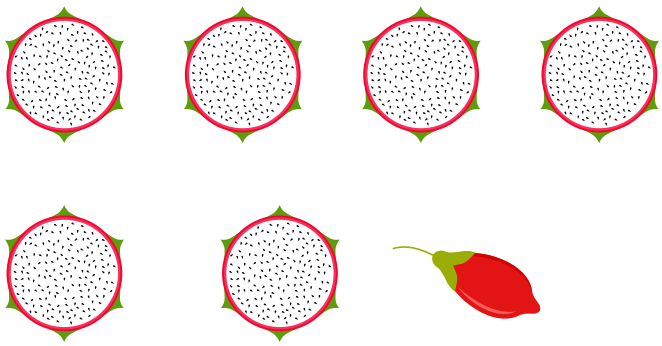

7 – ☐

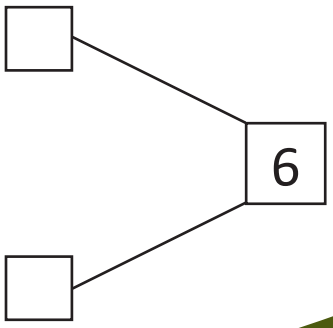

edubuzzkids.com © 2013. All Rights Reserved.