NAME _____ DATE _____

MEASUREMENT AND ESTIMATION

Measure various objects using centimeter rulers and meter sticks.

1) Measure 4 things in the class room with a meter stick or meter tape. List the four things and their length in meters.

Object and its name	Length in meters
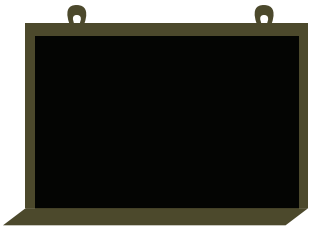 Book	___ meters.
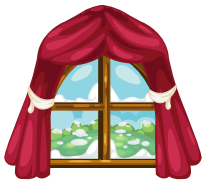 Window	___ meter.
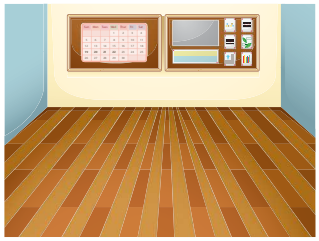 Class room	___ meters.
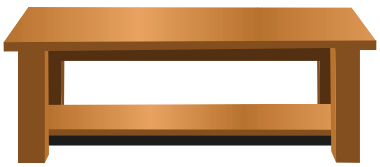 Table	___ meters.

edubuzzkids.com © 2015. All Rights Reserved.