NAME _____ DATE _____

ADD OR SUBTRACT

Do the following subtractions.

Example:

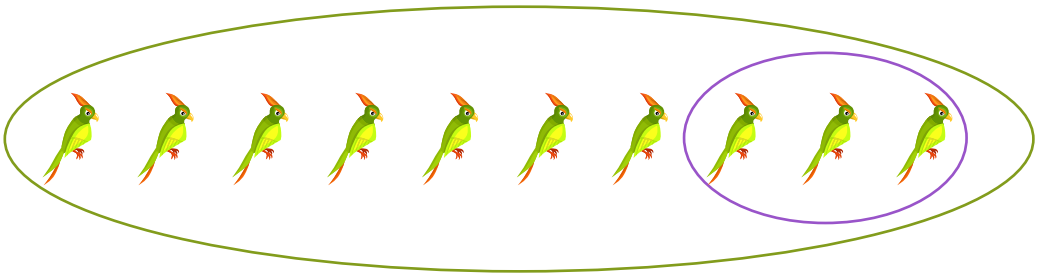

10 – 3 = 7

1)

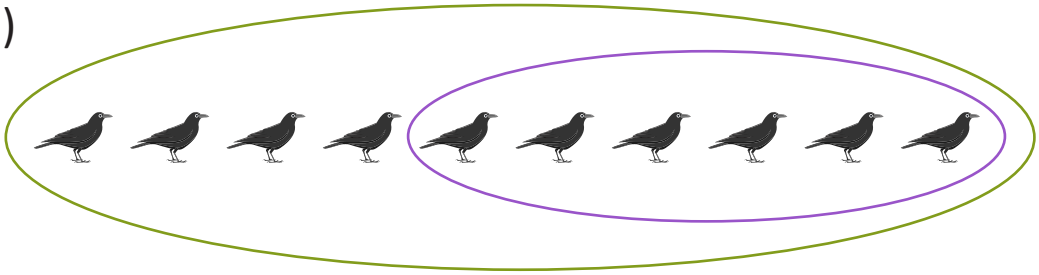

10 – ___ = 4

2)

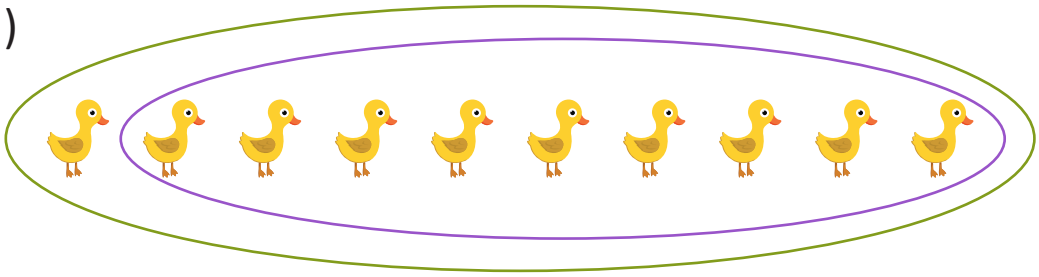

10 – ___ = 1

3)

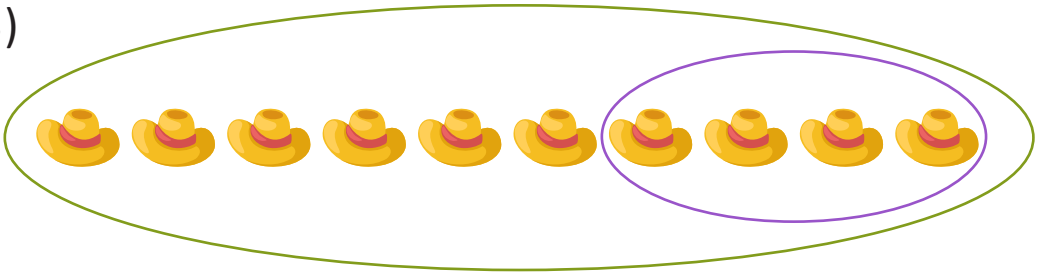

10 – ___ = 6

4)

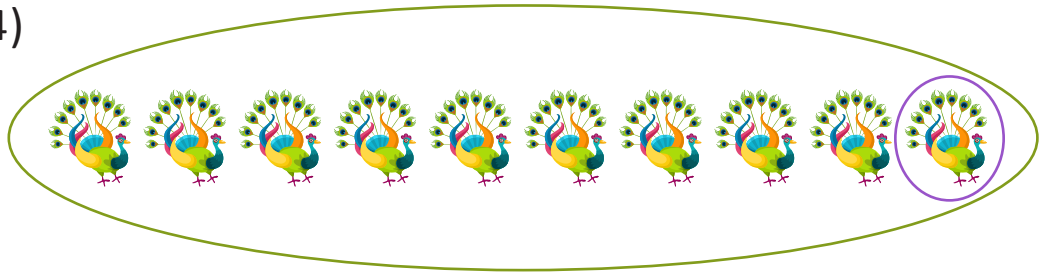

10 – ___ = 9

edubuzzkids.com © 2015. All Rights Reserved.