NAME _____ DATE _____

ADDITION OR SUBTRACTION

Solve vertically or using mental math. Draw chips on place values chart and unbundle if needed.

1) 501 – 316 = _____

Numbers	Hundreds	Tens	Ones
501	100 100 100 100 100	10 10 10 10 10 10 10 10 10 10	1 1 1 1 1 1 1 1 1 1 1
501 – 316			

2) 700 – 509 = _____

Numbers	Hundreds	Tens	Ones
700	100 100 100 100 100 100 100	10 10 10 10 10 10 10 10 10 10	1 1 1 1 1 1 1 1 1 1
700 – 509			

edubuzzkids.com © 2015. All Rights Reserved.