NAME _____ DATE _____

COUNTING MONEY BY USING COINS

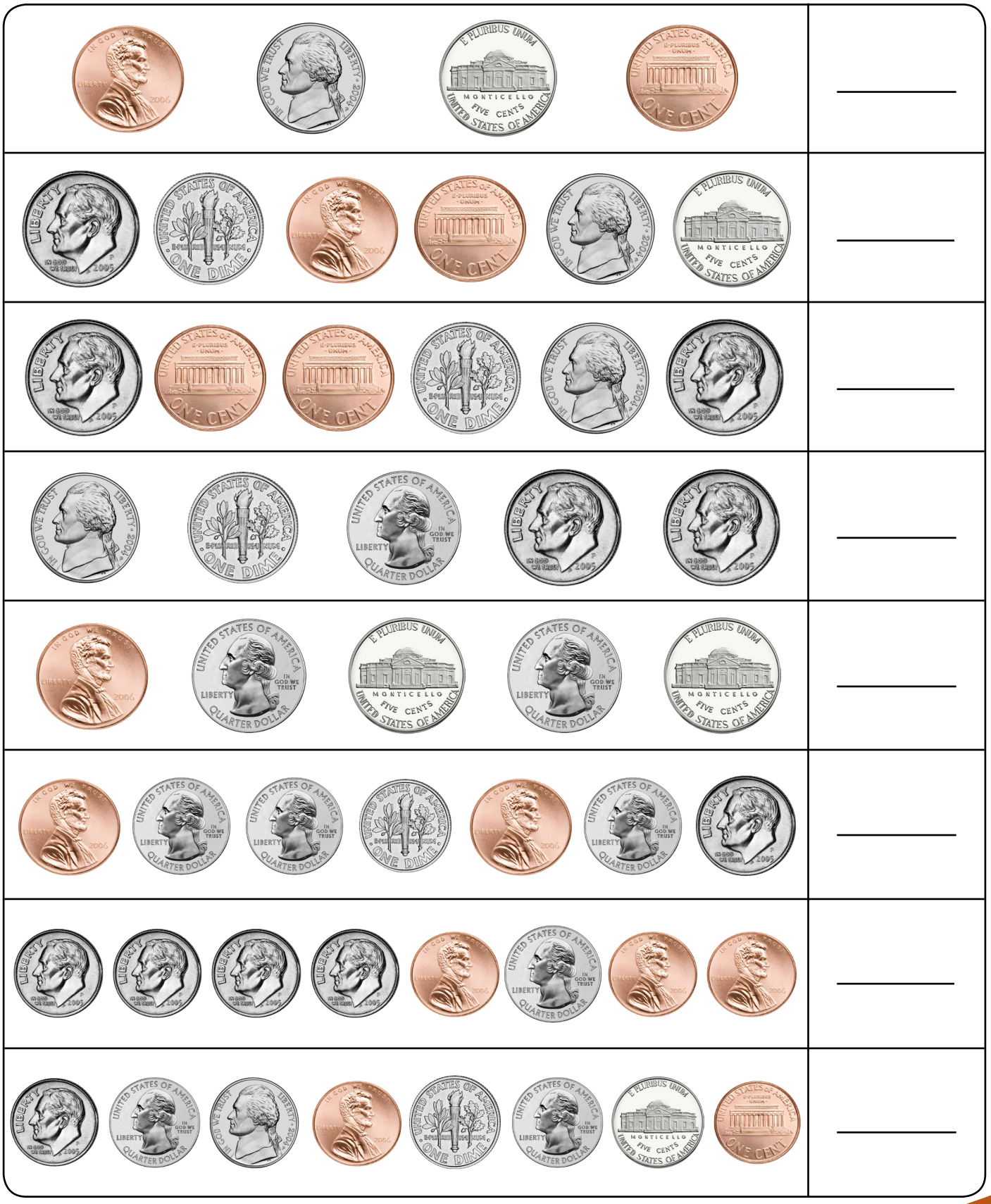

Count or add to find the total value of each group of coins. Write the value.

edubuzzkids.com © 2015. All Rights Reserved.