NAME _____ DATE _____

APPLICATION OF FRACTIONS TO TELL TIME

Construct a paper clock by partitioning a circle into halves and quarters and tell time to the half hour or quarter hour.

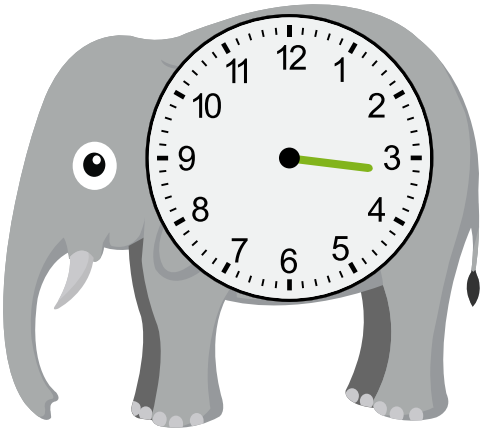

Draw the minute hand on the clock to show the correct time.

3:25

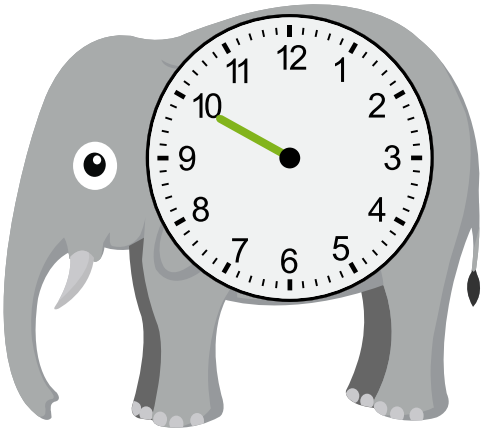

10:10

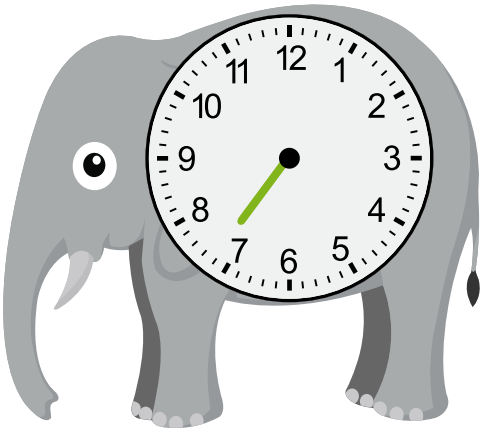

7:15

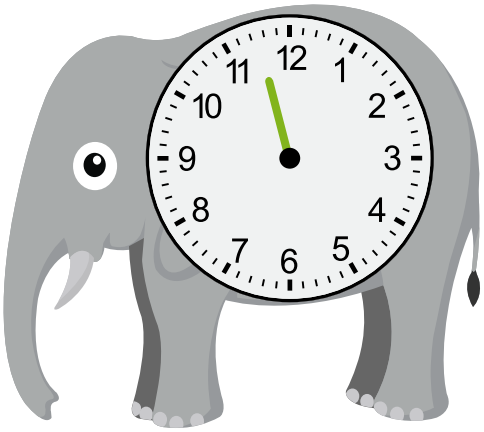

11:40

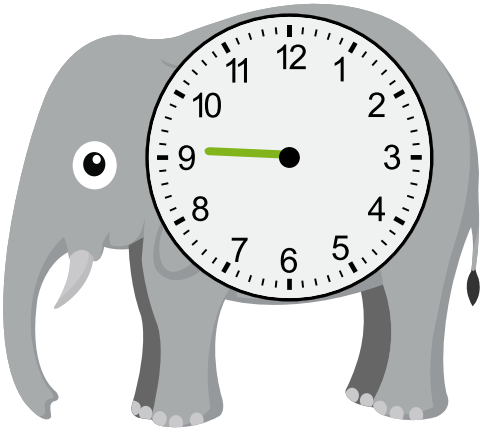

9:25

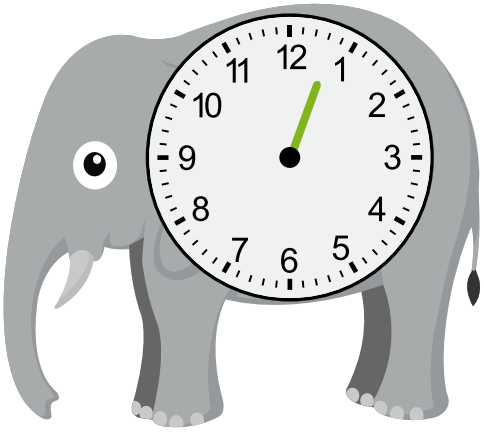

12:50

edubuzzkids.com © 2015. All Rights Reserved.