NAME _____ DATE _____

FOUNDATION CONCEPT FOR MULTIPLICATION

Learn the multiplication by repeated addition.

1)

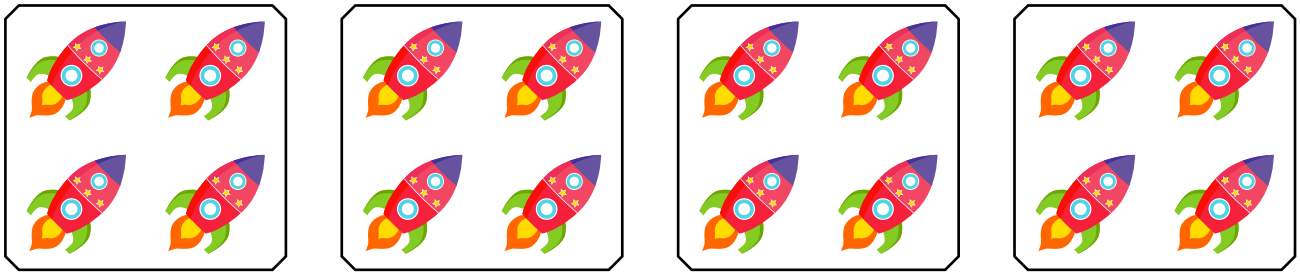

Solution:

= __ + __ + __ + __ = ___.

= 4 groups of 4 = ___.

2)

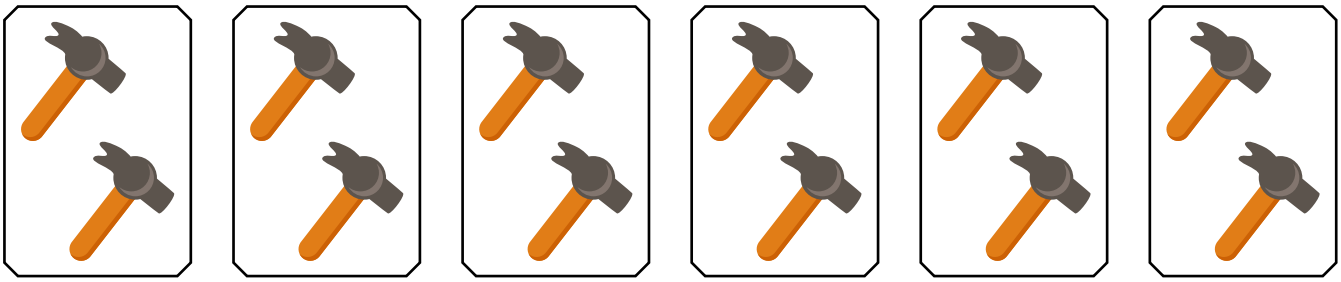

Solution:

= __ + __ + __ + __ + __ + __ = ___.

= __ groups of __ = ___.

edubuzzkids.com © 2015. All Rights Reserved.