NAME _____ DATE _____

ADDITION

Count, add and write the correct number.

Example:

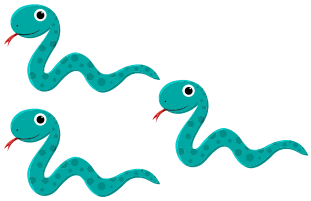

Add

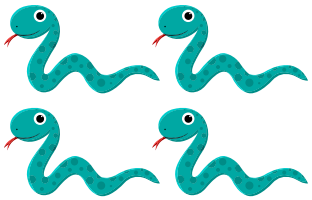

3 + 4 = 7

Give

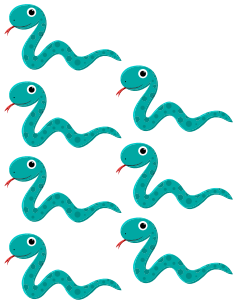

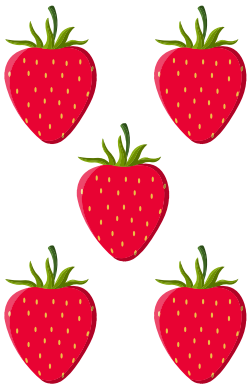

Add

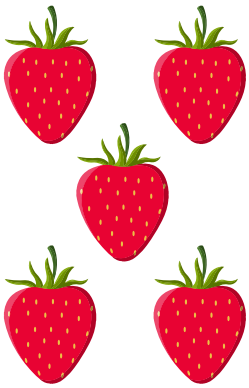

5 + 5 =

Give

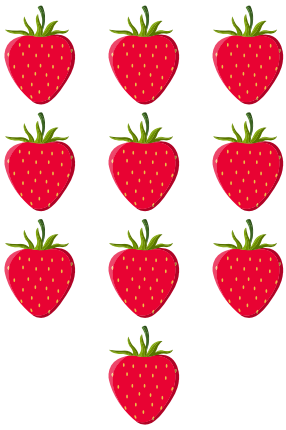

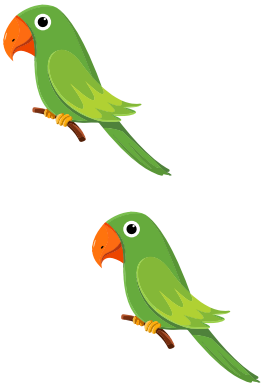

Add

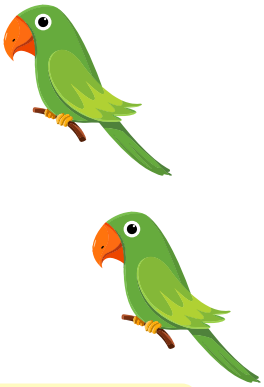

2 + 2 =

Give

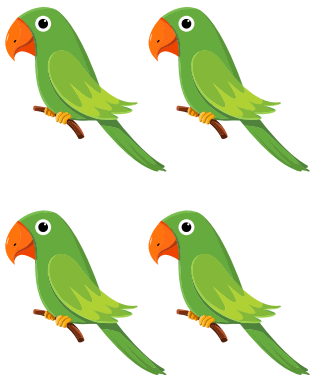

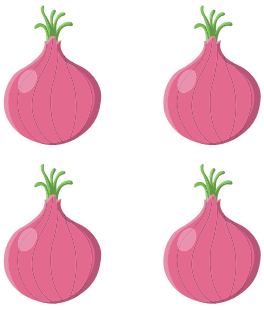

Add

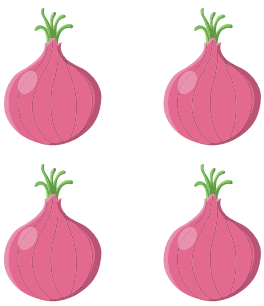

4 + 4 =

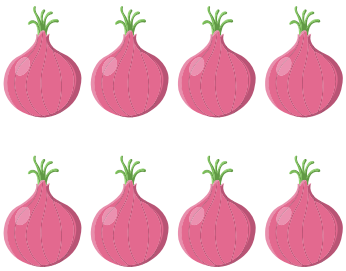

Give

edubuzzkids.com © 2013. All Rights Reserved.