NAME _____ DATE _____

COMPARING

For each pair, write the number of items in each set. Circle the set with fewer items.

1)

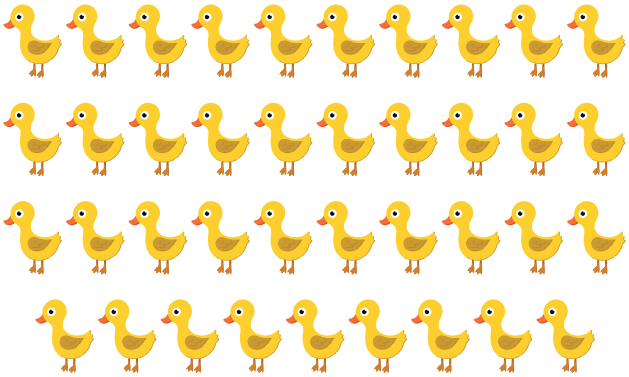

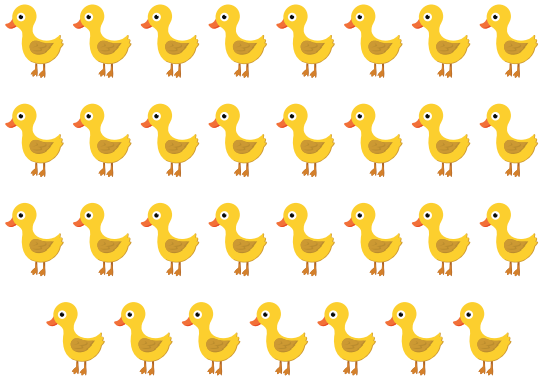

____ ____

2)

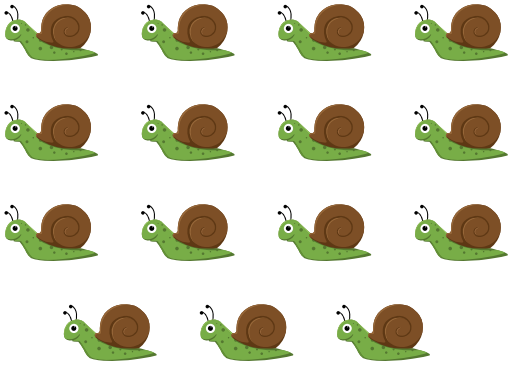

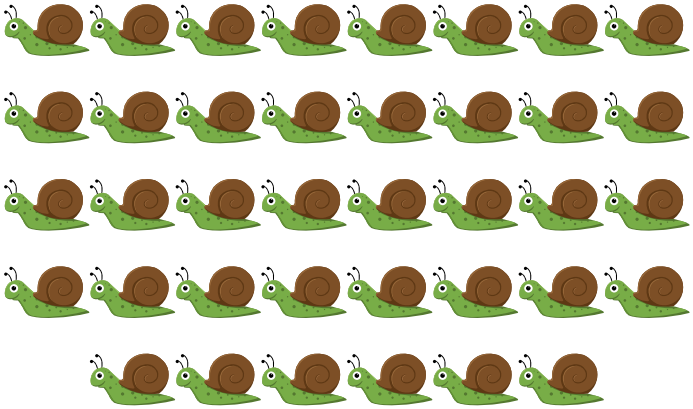

____ ____

3)

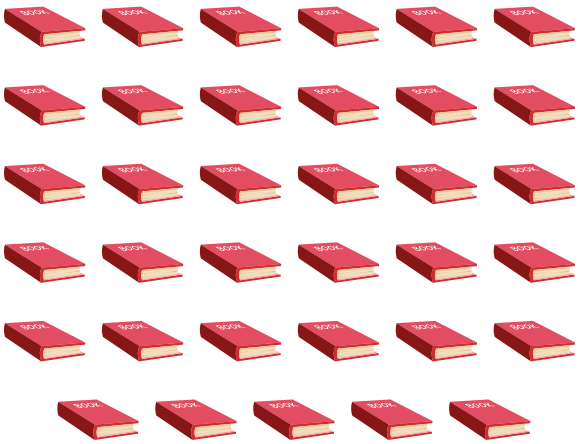

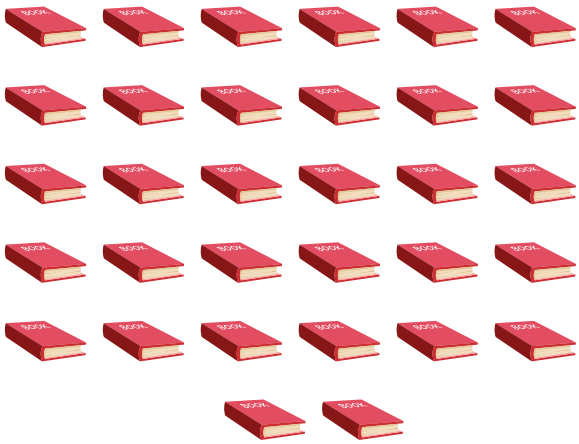

____ ____

edubuzzkids.com © 2013. All Rights Reserved.