NAME _____ DATE _____

FRACTIONS

Halves, thirds and fourths.

Example:

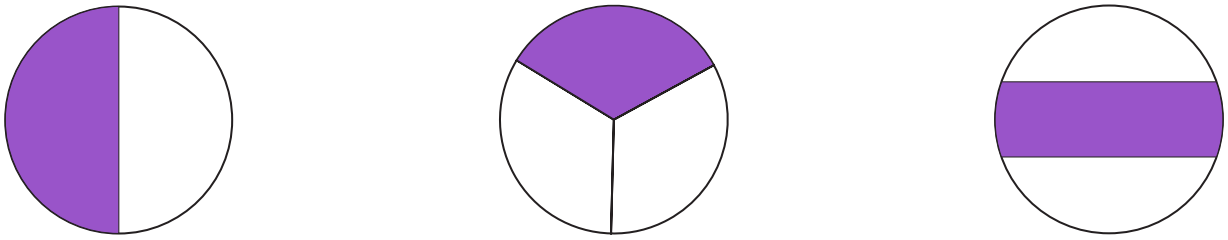

Which figure show a half of?

1.

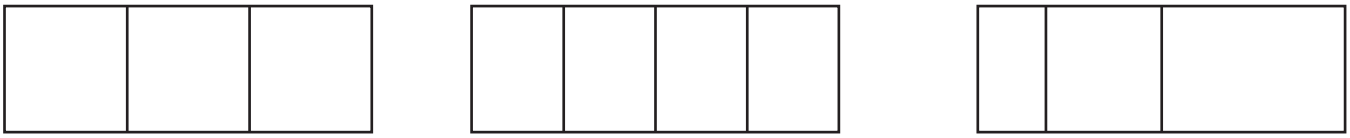

Which figure show a third of?

2.

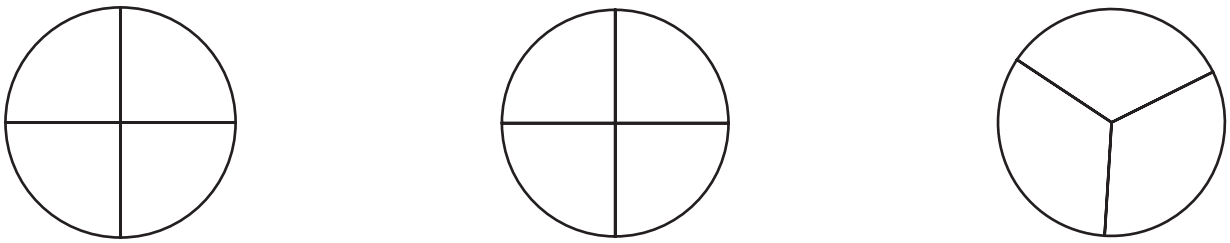

Which figure show a fourth of?

3.

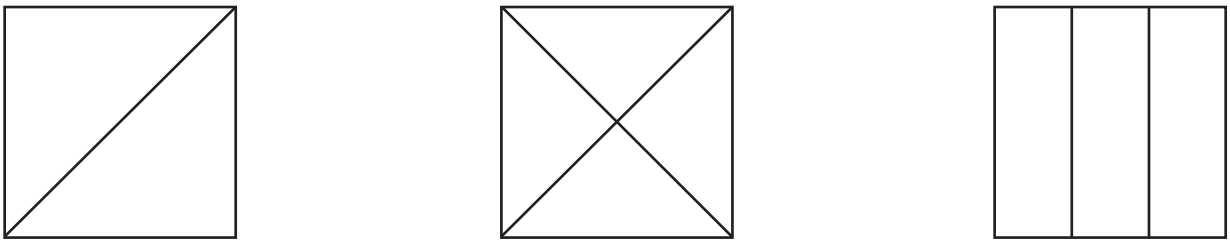

Which figure show a half of?

edubuzzkids.com © 2013. All Rights Reserved.