NAME _____ DATE _____

SYMMETRY

Divide the shapes into two equal parts

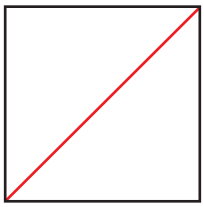

Example:

Draw a line to make this square into 2 equal parts.

1.

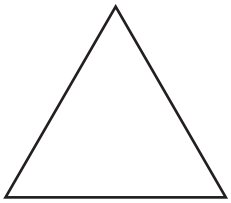

Draw a line to make this triangle into 2 equal parts.

2.

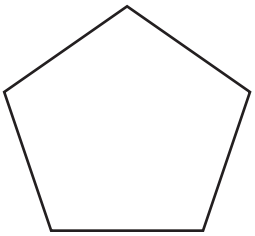

Draw a line to make this pentagon into 2 equal parts.

3.

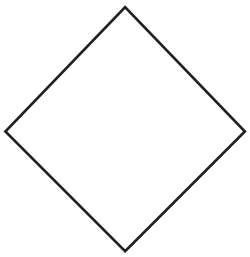

Draw a line to make this rhombus into 2 equal parts.

edubuzzkids.com © 2013. All Rights Reserved.