NAME _____ DATE _____

# ADDITIONS - ADDING ONE MORE

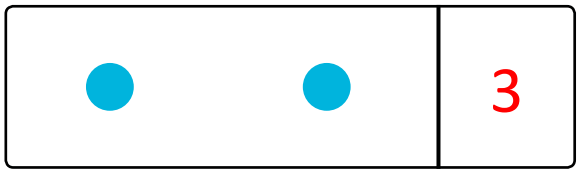

**Write the number that is 1 more.**

**Example:**

1) 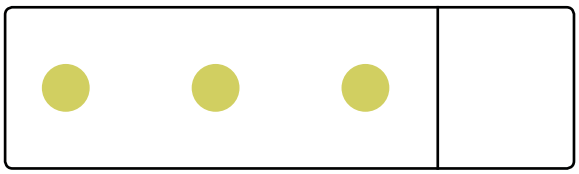

2) 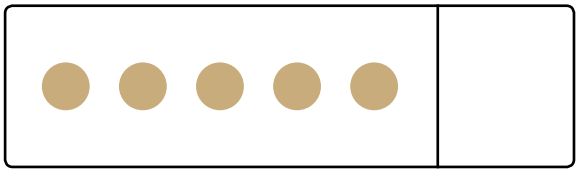

3) 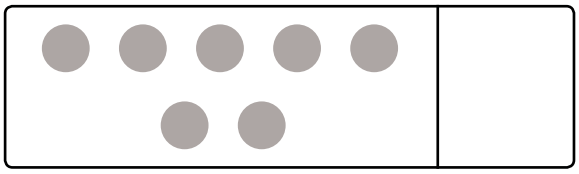

4) 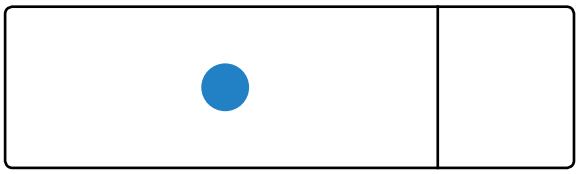

5) 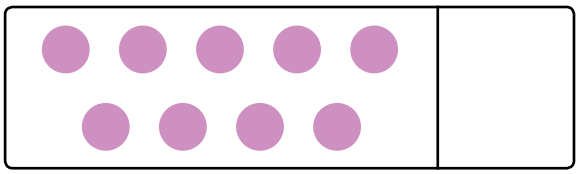

6) 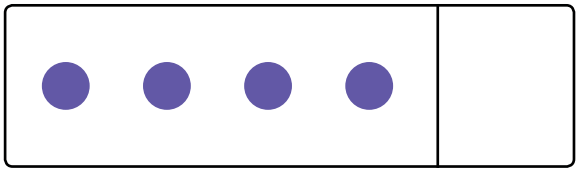

7) 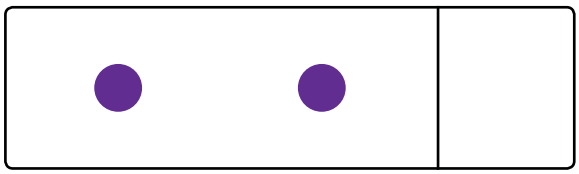

8) 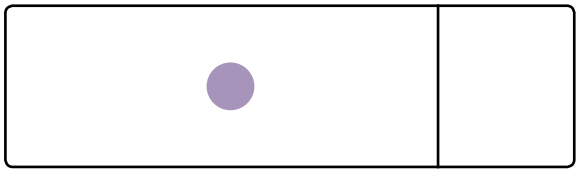

9) 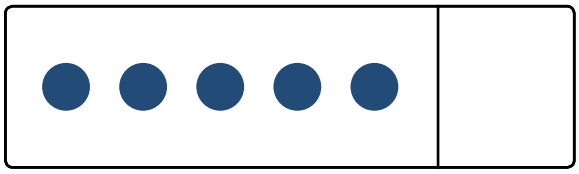

10) 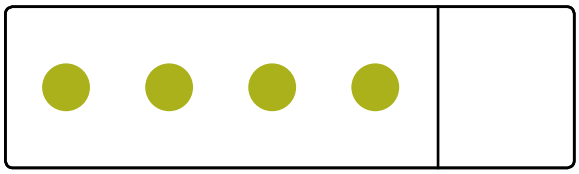

11) 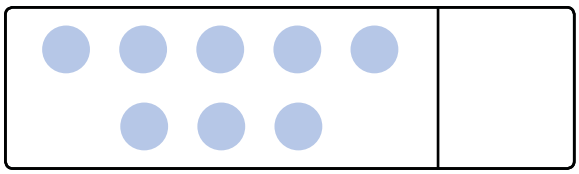

12) 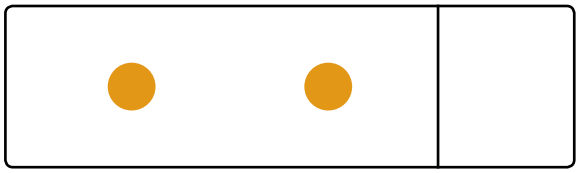

edubuzzkids.com © 2013. All Rights Reserved.