NAME _____ DATE _____

ADDITION SENTENCES

Write an expression that in the given groups the number of objects are equal or not, if so write an equal sign between the groups.

1)

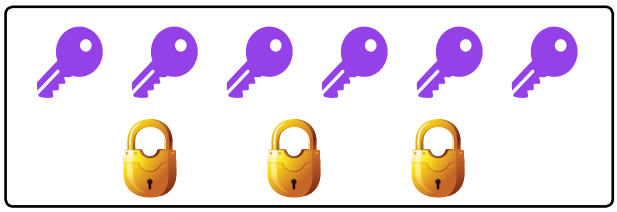

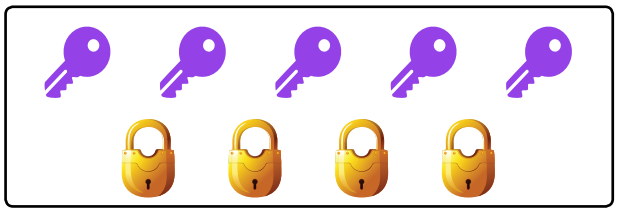

☐ + 3 ○ ☐ + 4

2)

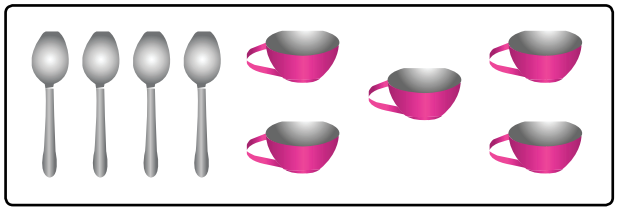

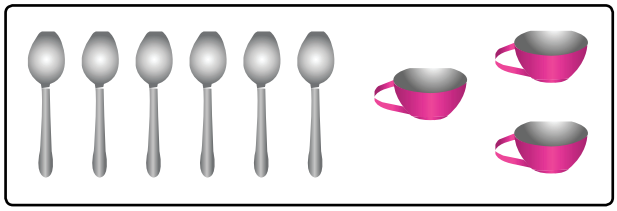

☐ + 5 ○ 6 + ☐

3)

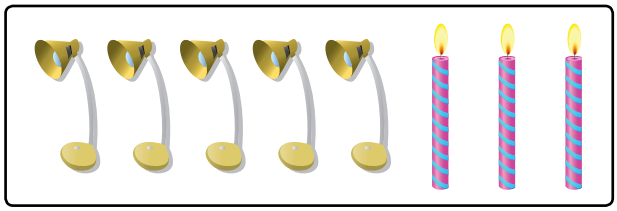

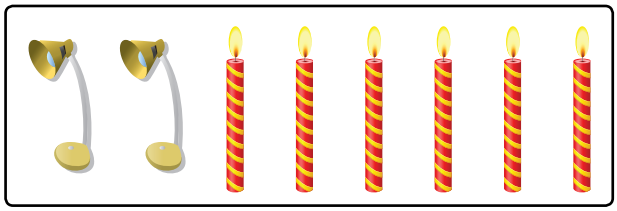

5 + ☐ ○ ☐ + 6

4)

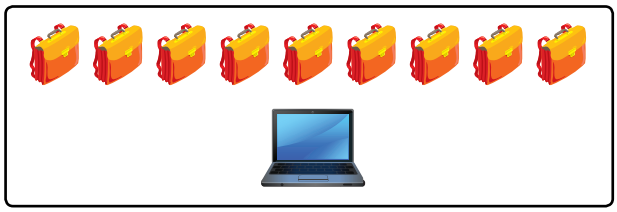

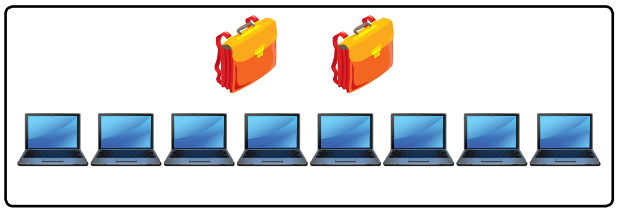

☐ + 1 ○ 2 + ☐

edubuzzkids.com © 2013. All Rights Reserved.