NAME _____ DATE _____

WAYS TO MAKE 10!

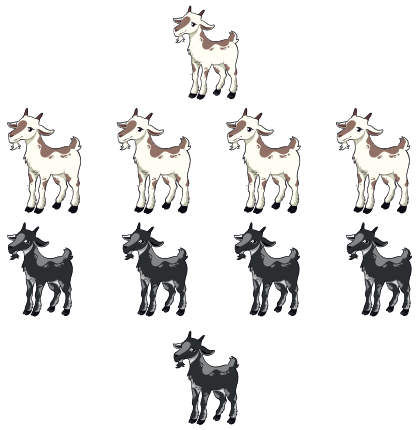

Use the picture to help you write all of the different ways to make 10.

☐ + 5

5 + ☐

10 → ☐, ☐

☐ → 5

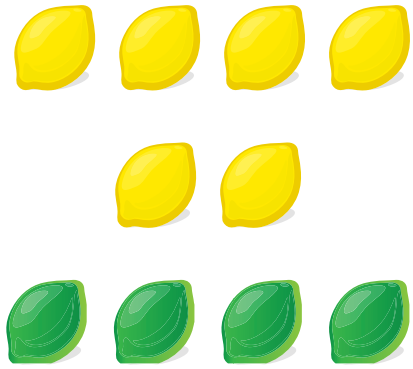

☐ + 4

4 + ☐

6 → ☐, ☐

4 → ☐

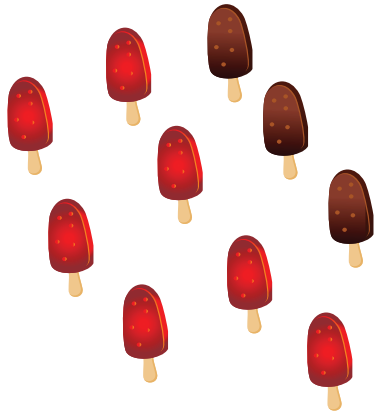

☐ + 3

3 + ☐

☐ → 3, ☐

☐ → 7

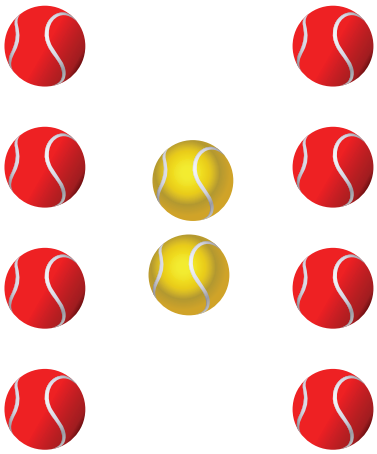

8 + ☐

☐ + 8

8 → ☐, ☐

☐ → 2

edubuzzkids.com © 2013. All Rights Reserved.

EDUBUZZ KIDS