NAME _____ DATE _____

WAYS TO MAKE 9!

Match the followings to show the partners of 9.

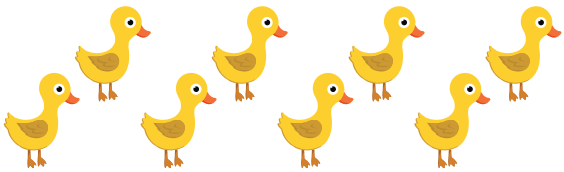

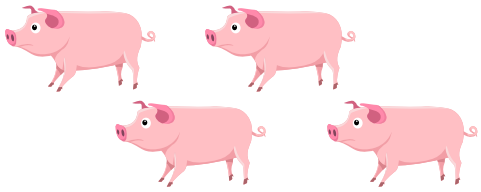

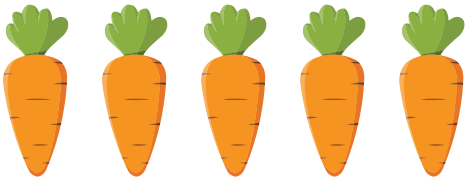

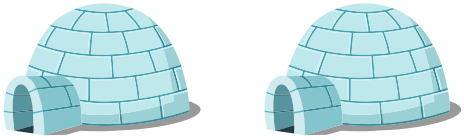

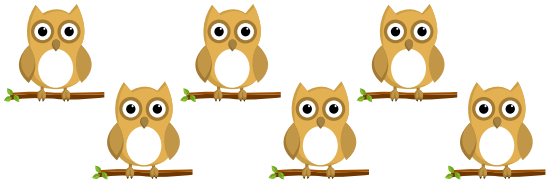

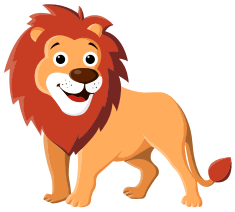

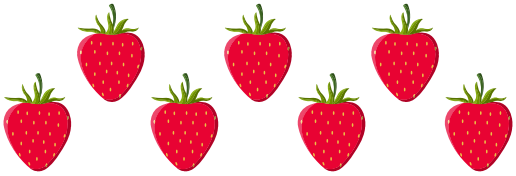

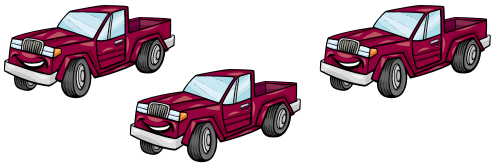

Then write a number bond for each partner.

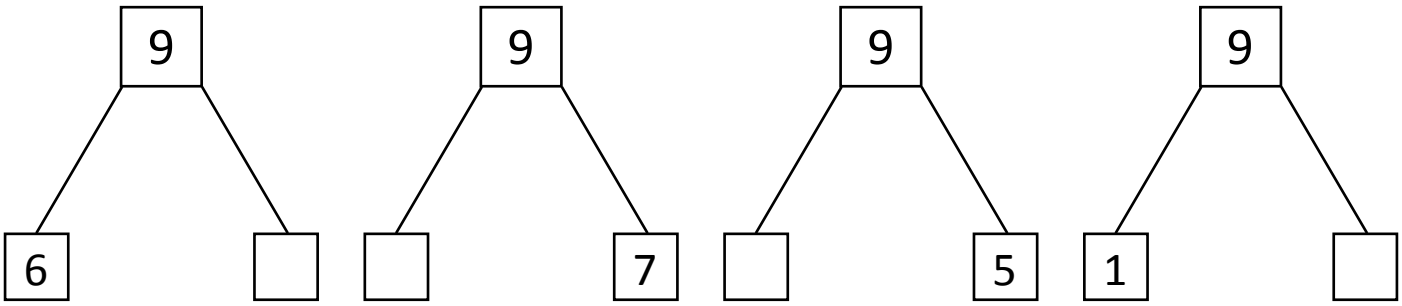

edubuzzkids.com © 2013. All Rights Reserved.