NAME _____ DATE _____

NUMBER BOND

Addition word problems using number bonds.

1)

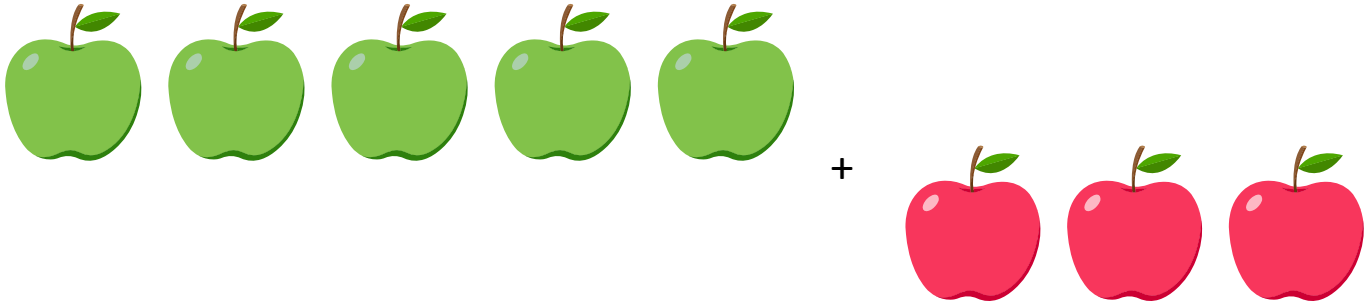

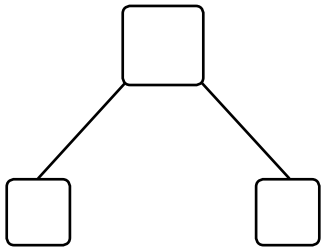

Use the picture to tell a math story.

☐ + ☐ = ☐

There are ___ green apples.

There are ___ red apples.

Altogether, there are ___ apples.

2)

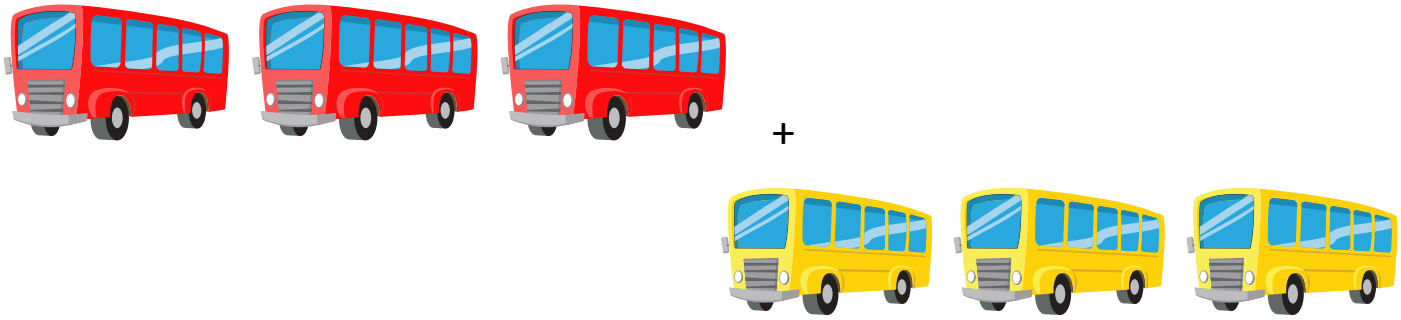

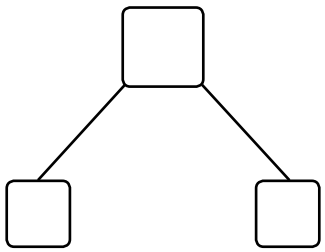

Use the picture to tell a math story.

☐ + ☐ = ☐

There are ___ red buses.

There are ___ yellow buses.

Altogether, there are ___ buses.

edubuzzkids.com © 2013. All Rights Reserved.