NAME _____ DATE _____

NUMBER BOND

Addition word problems using number bonds.

1)

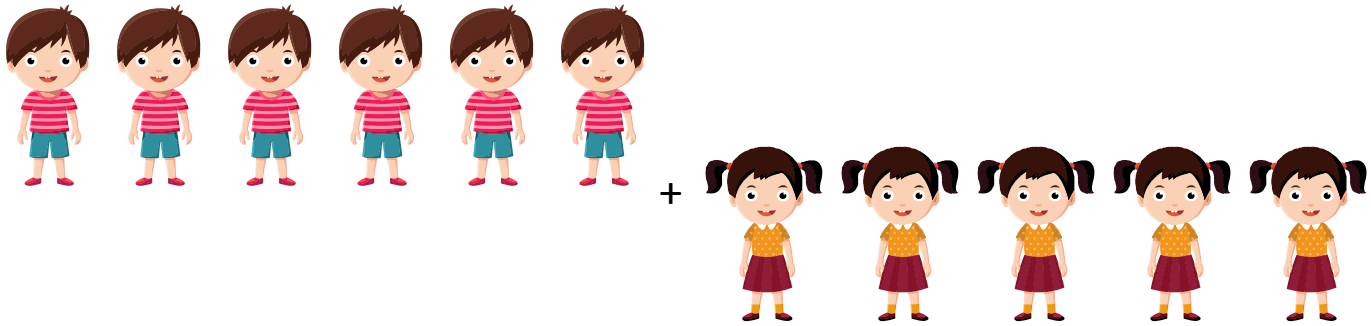

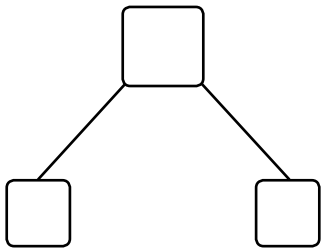

Use the picture to tell a math story.

☐ + ☐ = ☐

Write a number sentence to tell the story.

Write a number bond to match your story.

There are ____ children in all.

2)

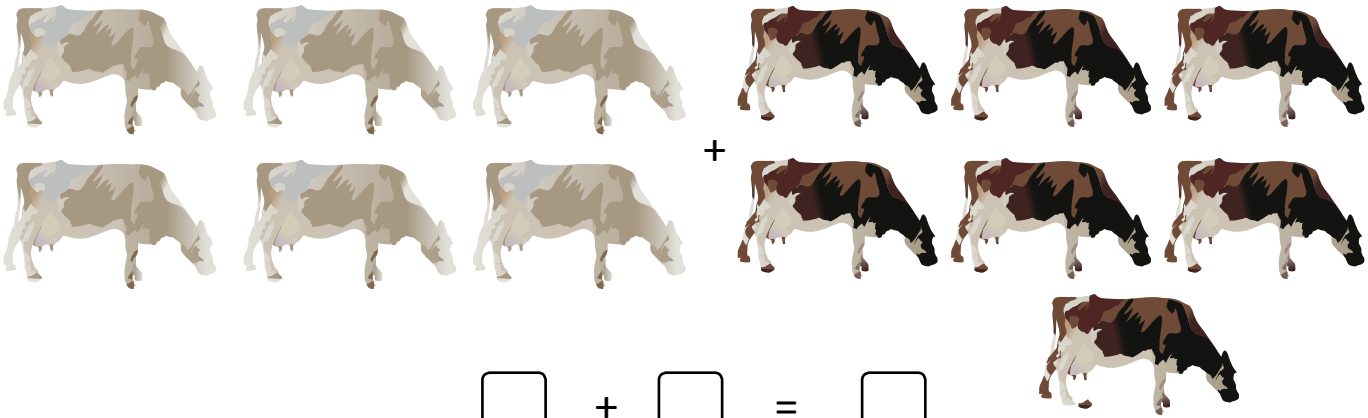

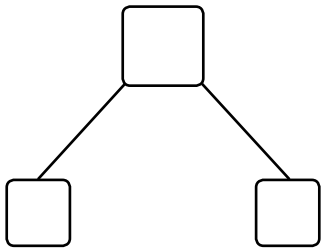

Use the picture to tell a math story.

☐ + ☐ = ☐

Write a number sentence to tell the story.

Write a number bond to match your story.

Number of total cows ____.

edubuzzkids.com © 2013. All Rights Reserved.