NAME _____ DATE _____

COUNTING

Write the number of dots in the given box. Ensure that 5 dots are circled. To make you easily to count the total.

1) 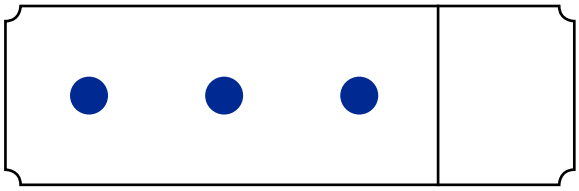

2) 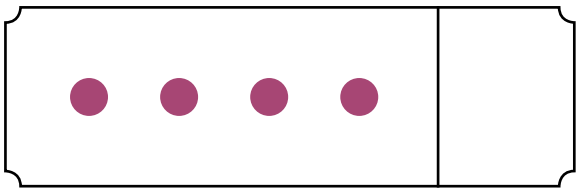

3) 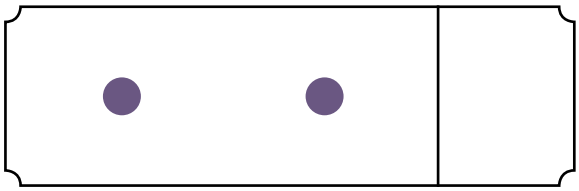

4) 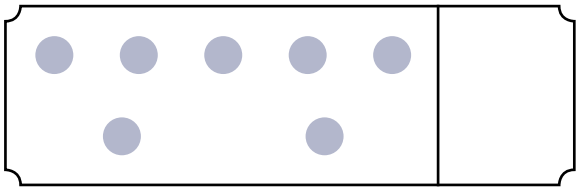

5) 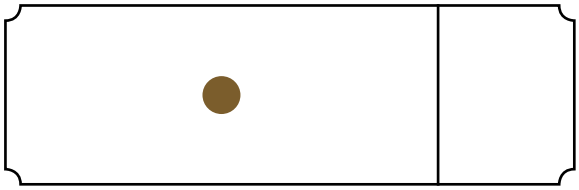

6) 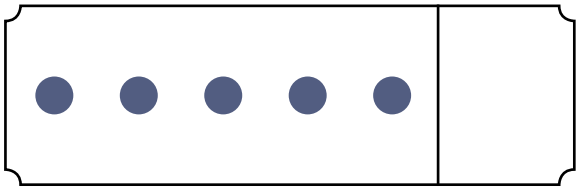

7) 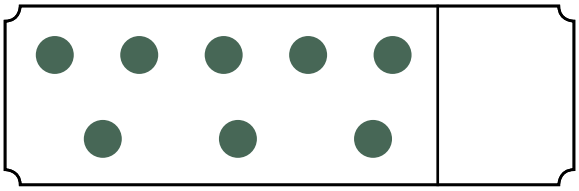

8) 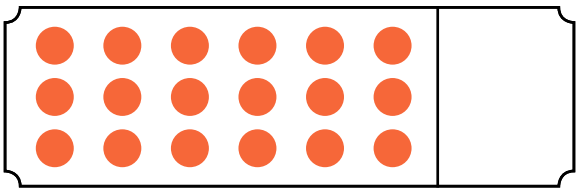

9) 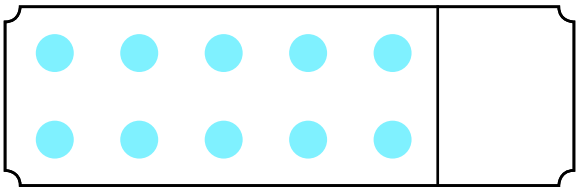

10) 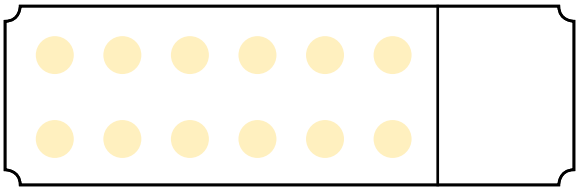

11) 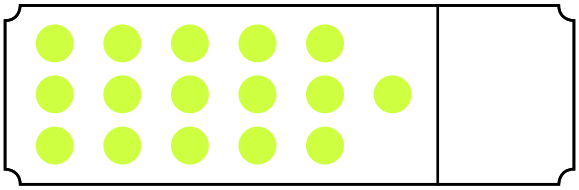

12) 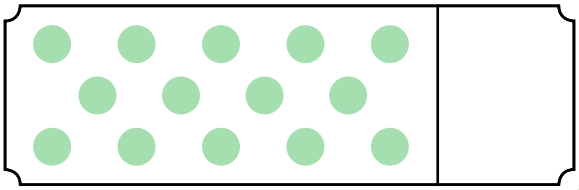

edubuzzkids.com © 2013. All Rights Reserved.