NAME _____ DATE _____

OBSERVING THE OBJECTS

Solve. You may draw or cross off (X) by observing the objects.

1)

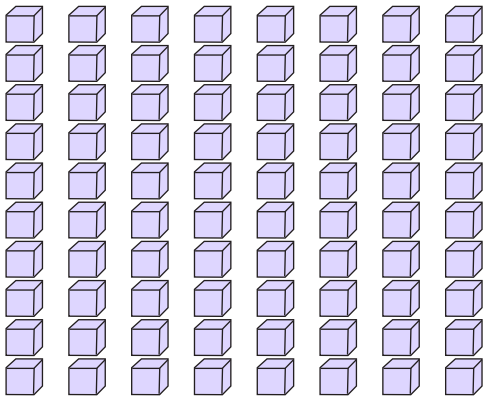

1 more than 80 is ___.

2)

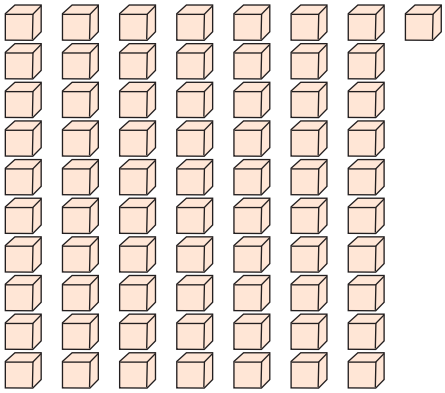

10 less than 71 is ___.

3)

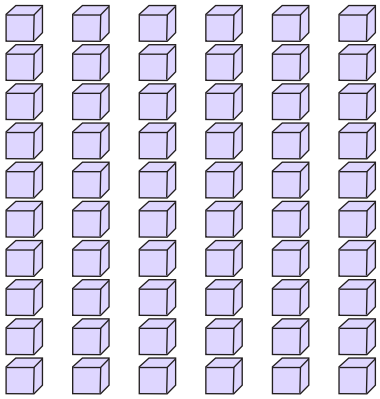

10 more than 60 is ___.

4)

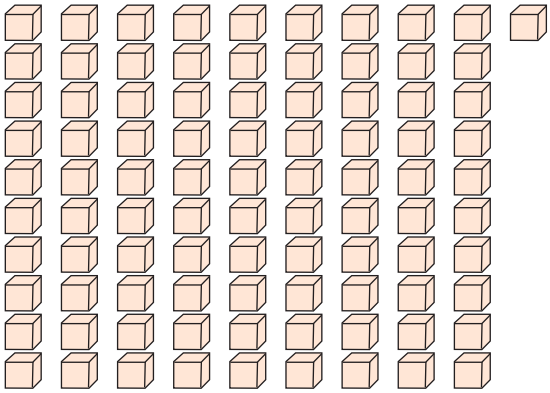

1 less than 91 is ___.

5)

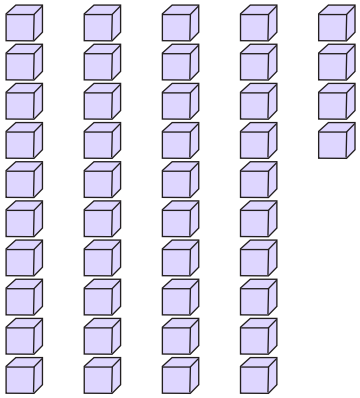

1 more than 44 is ___.

6)

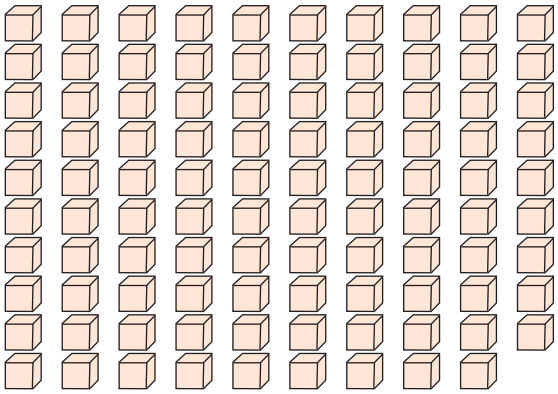

10 less than 99 is ___.

edubuzzkids.com © 2013. All Rights Reserved.