NAME _____ DATE _____

WAYS TO MAKE 5

Use the picture to help you write all of the different ways to make 5 using subtraction.

1)

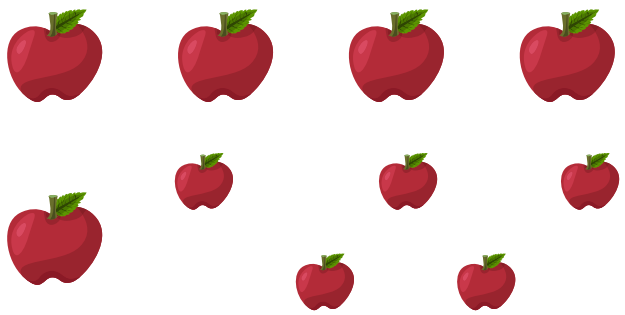

10 – ☐

☐ ☐ = 5

2)

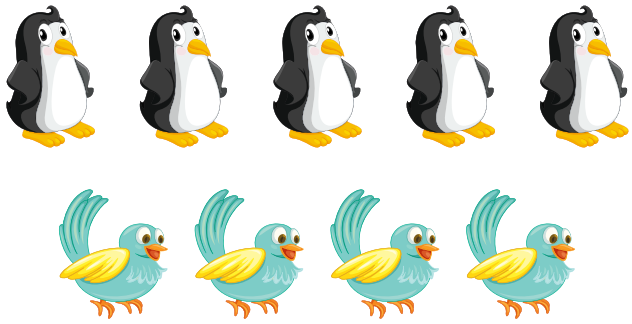

9 – ☐

☐ ☐ = 5

3)

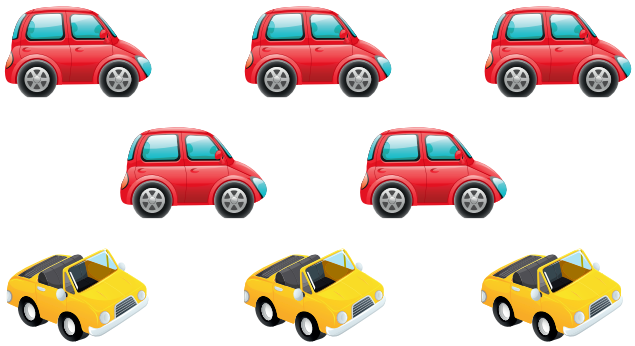

8 – ☐

☐ ☐ = 5

4)

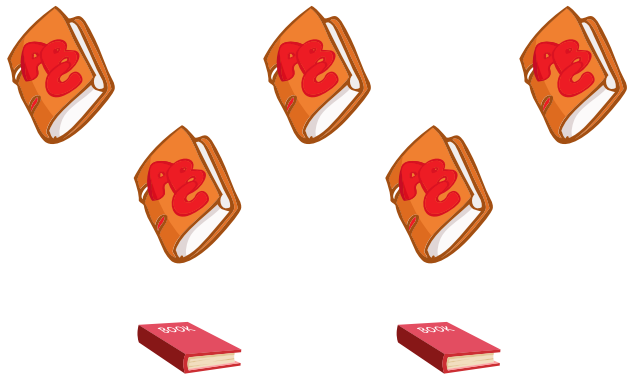

7 – ☐

☐ ☐ = 5

edubuzzkids.com © 2013. All Rights Reserved.