NAME _____ DATE _____

# SUBTRACTIONS

**Round 10 and subtract.**

13 − 8 = __.

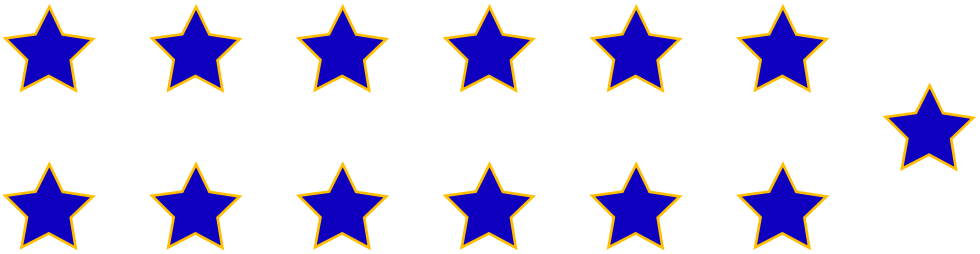

19 − 8 = ___.

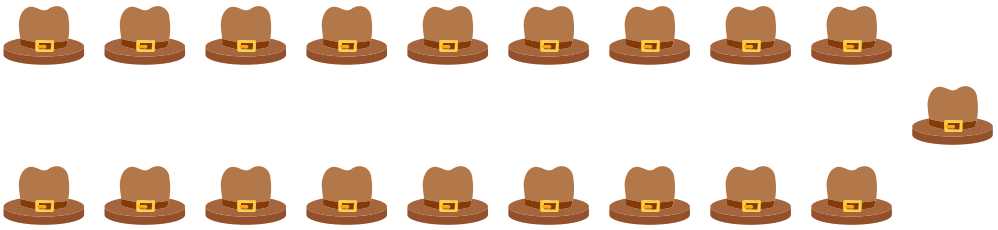

14 − 8 = __.

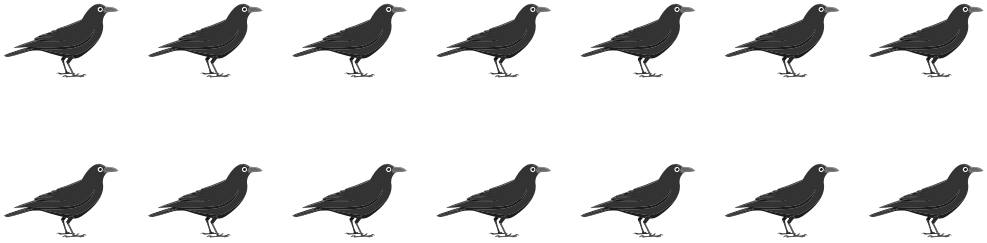

17 − 8 = __.

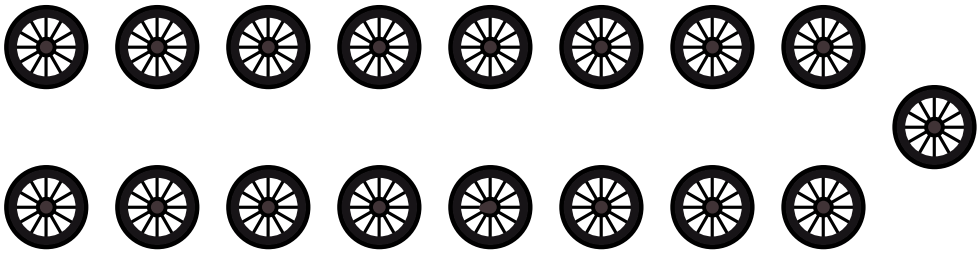

13 − 8 = __.

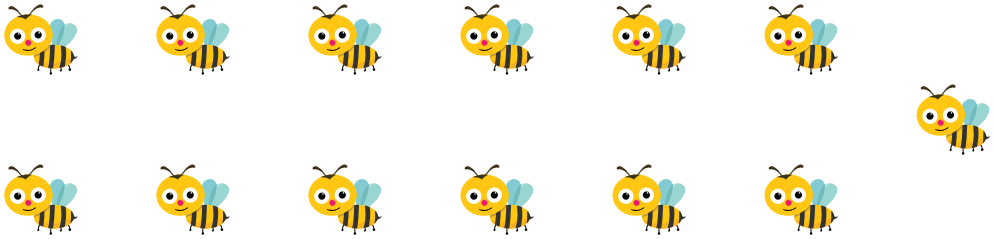

edubuzzkids.com © 2013. All Rights Reserved.