NAME _____ DATE _____

SUBTRACTIONS

Use 5 groups to complete the number bond. Write the 9- number sentence.

1)

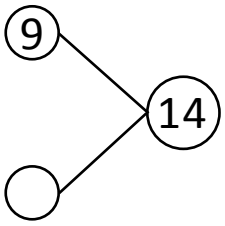

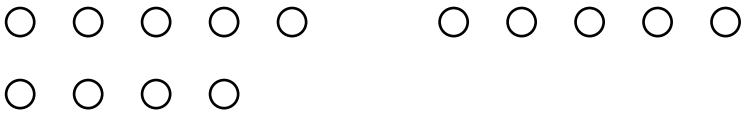

2)

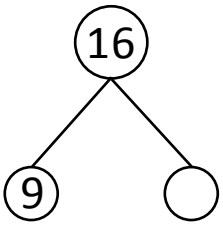

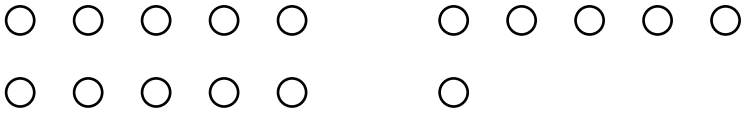

3)

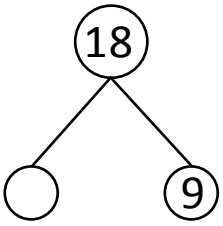

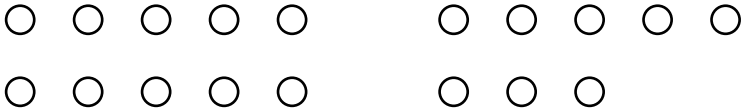

4)

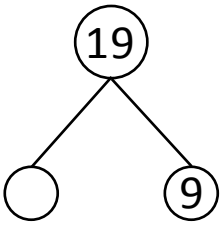

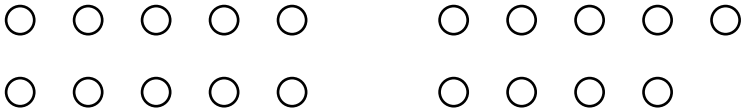

5)

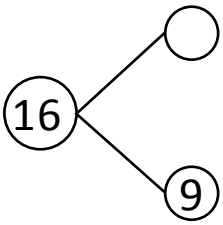

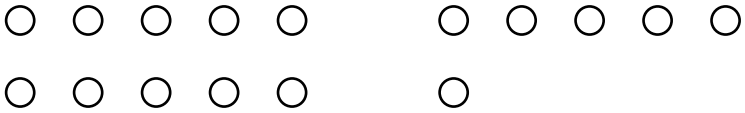

edubuzzkids.com © 2013. All Rights Reserved.