NAME _____ DATE _____

ADDITION/SUBTRACTION

Try to draw the correct numbers of pictures as you can.

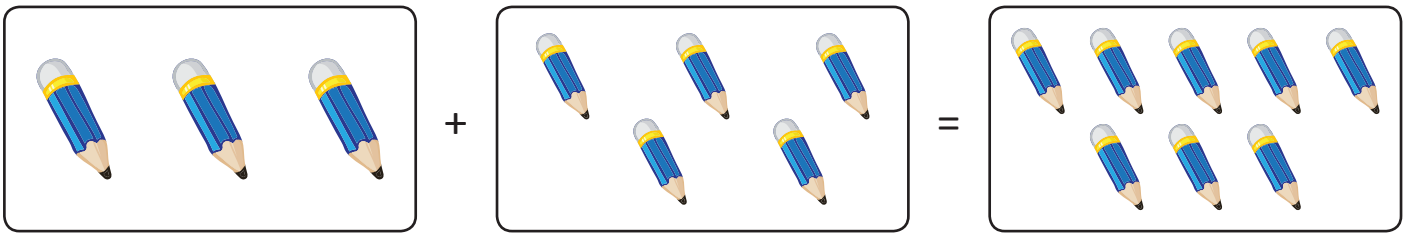

Example:

1)

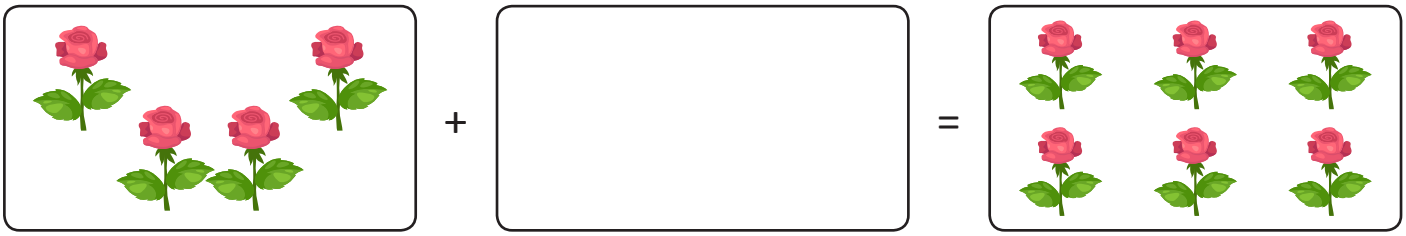

2)

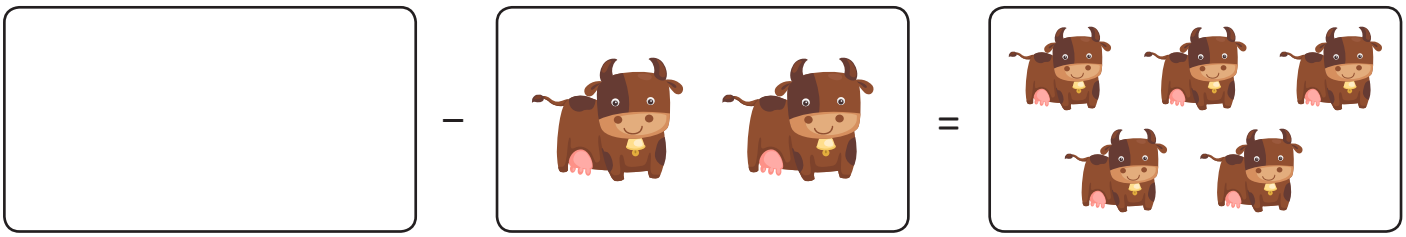

3)

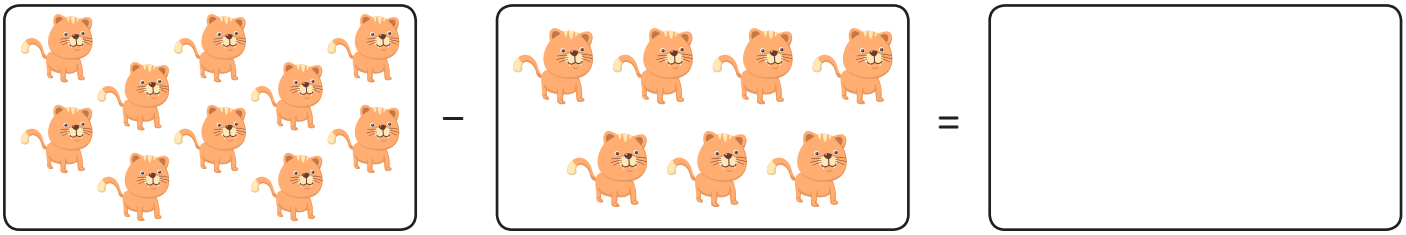

4)

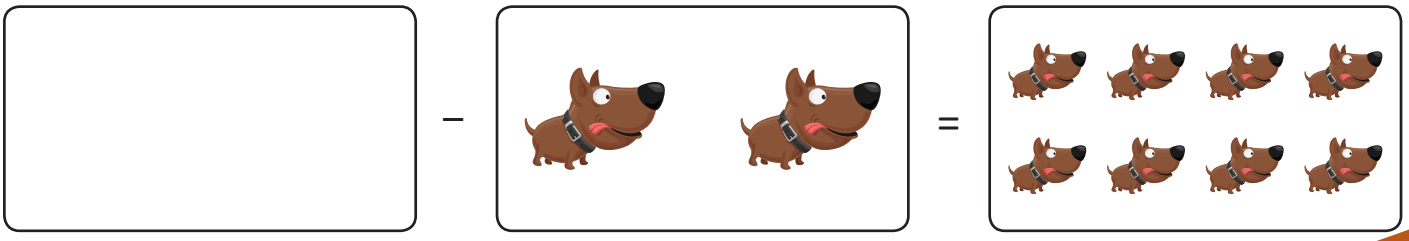

edubuzzkids.com © 2015. All Rights Reserved.