NAME _____ DATE _____

ADDITION OR SUBTRACTION

Solve each problem with a written strategy such as a tape diagram, a number bond, the arrow way, the vertical method or chips on place value chart.

The vertical method: (Using disks on the place value chart)

Numbers	Hundreds	Tens	Ones
240	100 100	10 10 10 10	
240 − 190			

240 − 190 = ____

Using chips on the place value chart:

Numbers	H	T	O
240	• •	• • • •	
240 − 190			

240 − 190 = ____

edubuzzkids.com © 2015. All Rights Reserved.