NAME _____ DATE _____

# COUNTING MONEY BY USING COINS

**Count or add to find the total value of each group of coins. Write the value.**

| | |
|---|---|
| 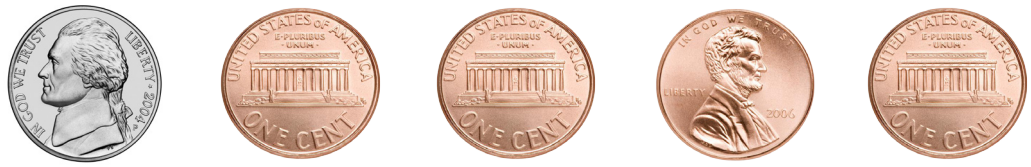 | _____ |
| 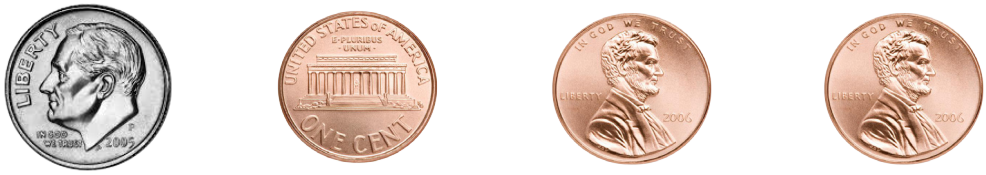 | _____ |
| 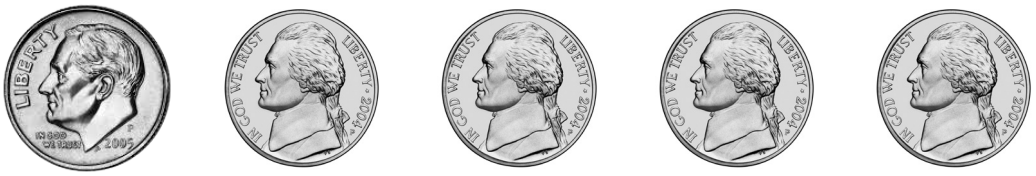 | _____ |
| 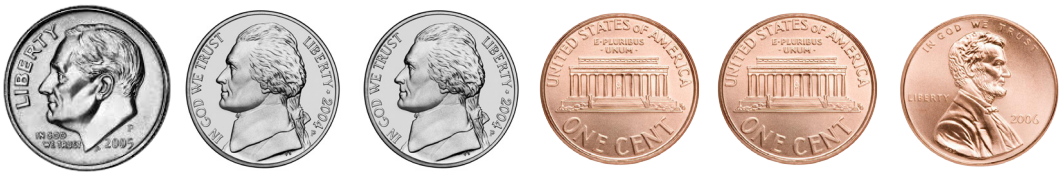 | _____ |
| 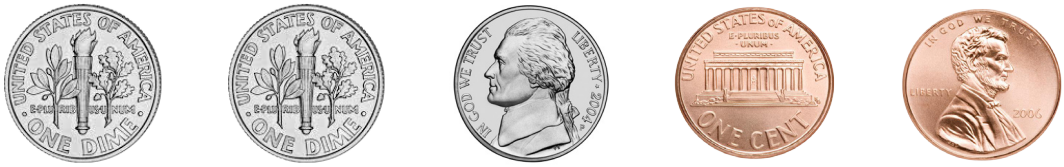 | _____ |
| 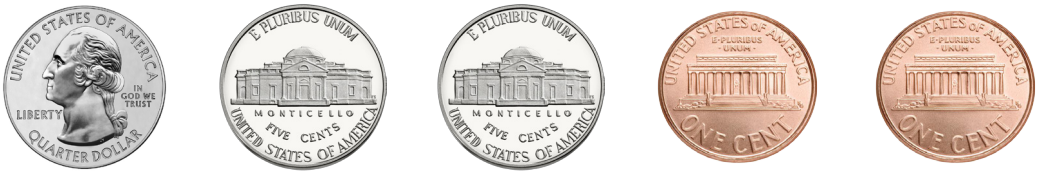 | _____ |
| 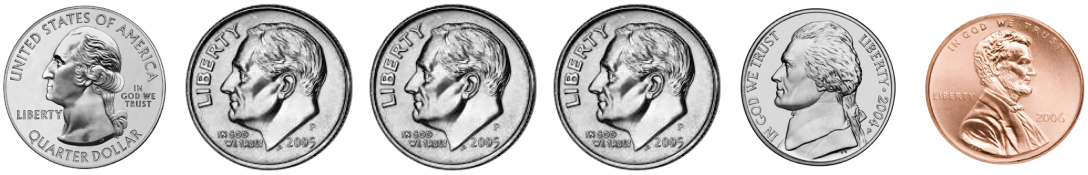 | _____ |
| 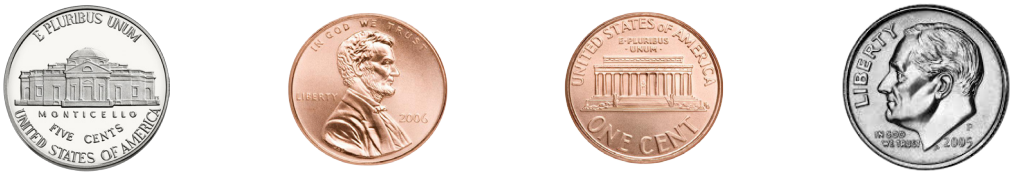 | _____ |

edubuzzkids.com © 2015. All Rights Reserved.