NAME _____ DATE _____

DIFFERENT COINS AND THEIR VALUES

Use the fewest number of coins to make a given value.

1) Show 55 cents two ways. Use the fewest possible coins on the right below.

a)

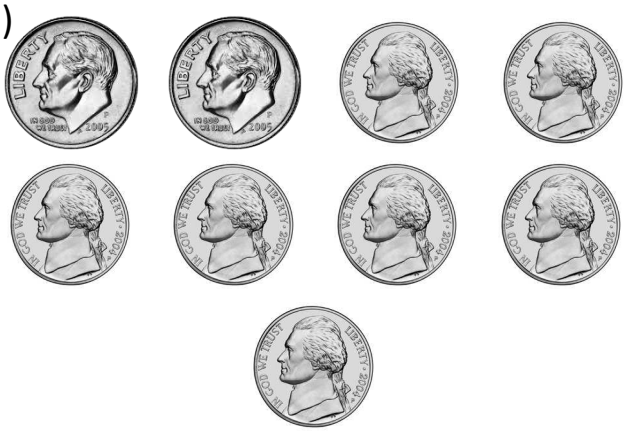

b) Fewest coins

2) Show 66 cents two ways. Use the fewest possible coins on the right below.

a)

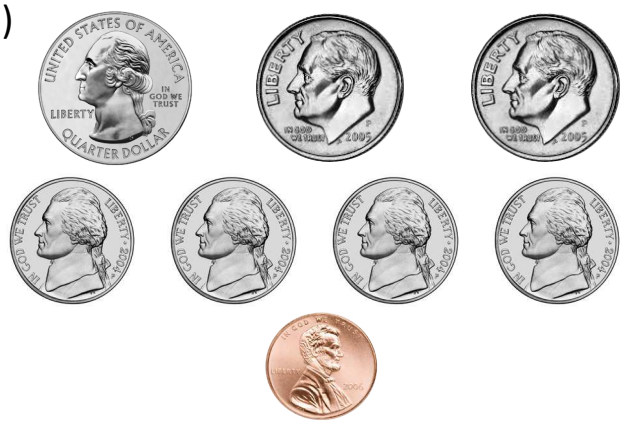

b) Fewest coins

3) Show 80 cents two ways. Use the fewest possible coins on the right below.

a)

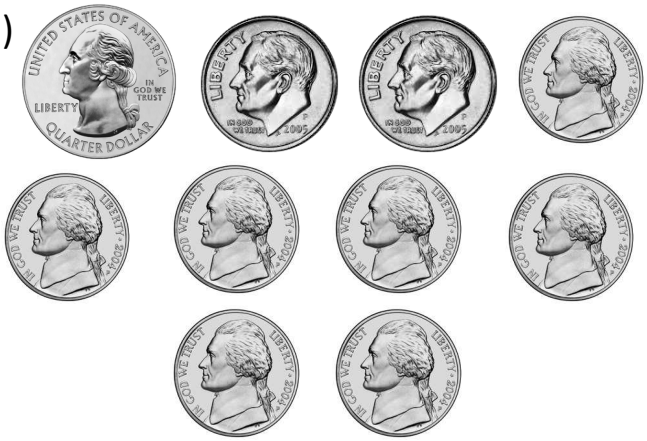

b) Fewest coins

edubuzzkids.com © 2015. All Rights Reserved.